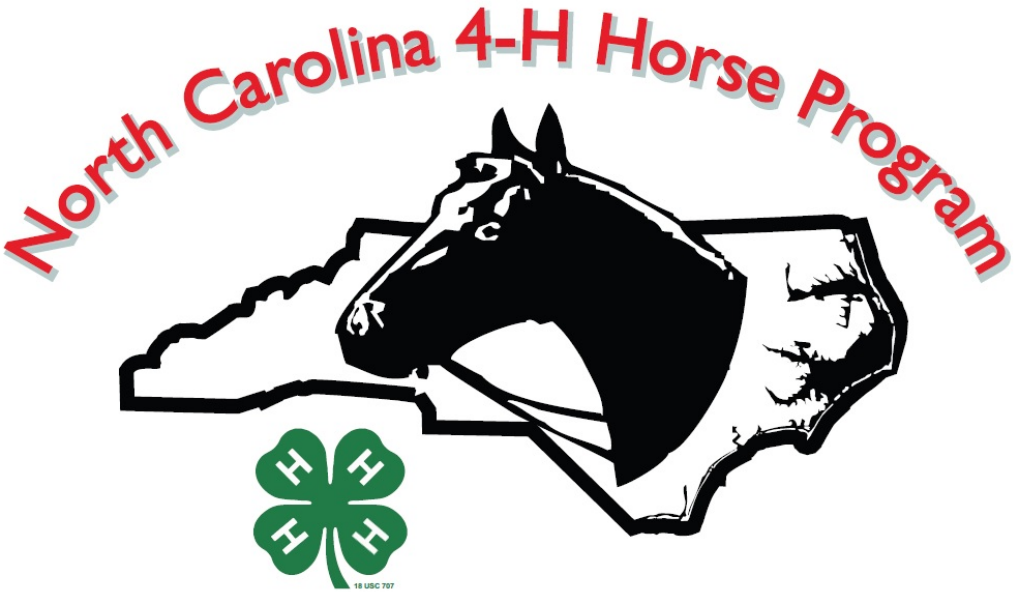

2016 NC 4-H Horse Program State Hippology Contest

Junior Division

March 5, 2016

1.

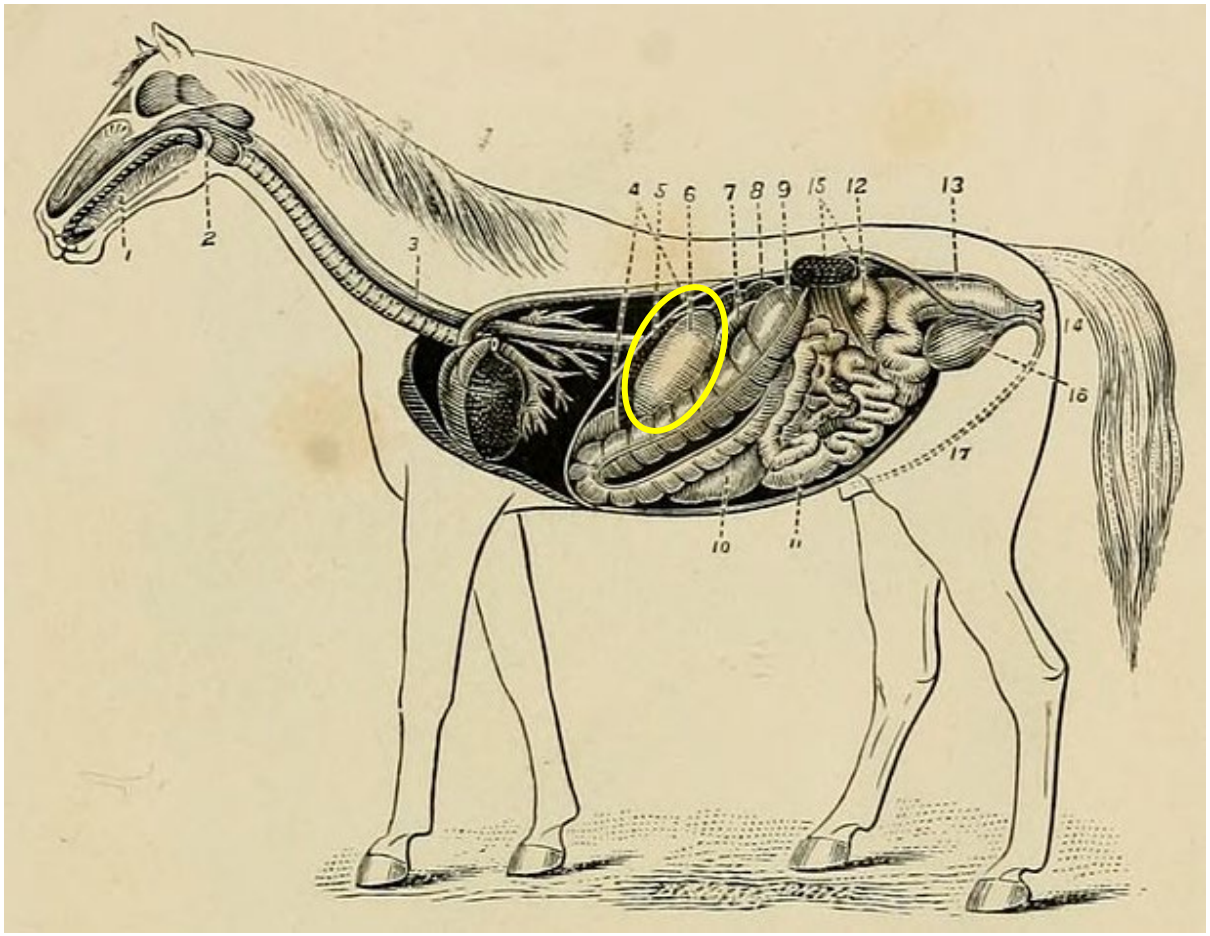

Identify the circled structure, labeled “6.”

A. Esophagus

B. Heart

C. Stomach

D. Small Intestine

By Internet Archive Book Images [No restrictions], via Wikimedia Commons

2.

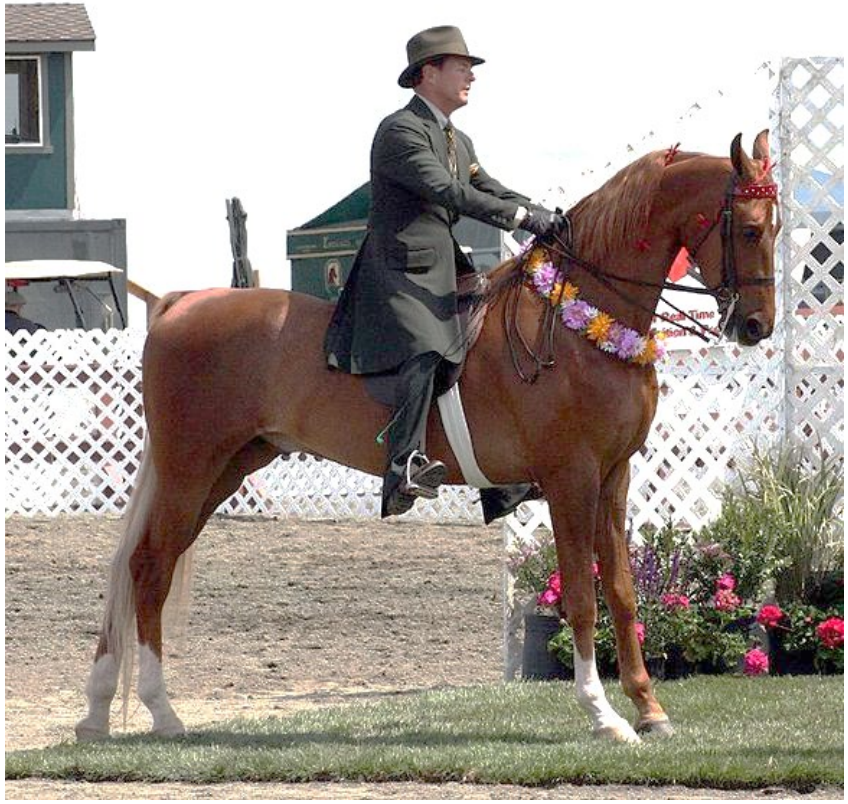

Identify this breed of horse.

By Just chaos (originally posted to Flickr) [CC BY 2.0 (http://creativecommons.org/licenses/by/2.0)], via Wikimedia Commons

A. Arabian

B. Paso Fino

C. Saddlebred

D. Tennessee Walking Horse

3.

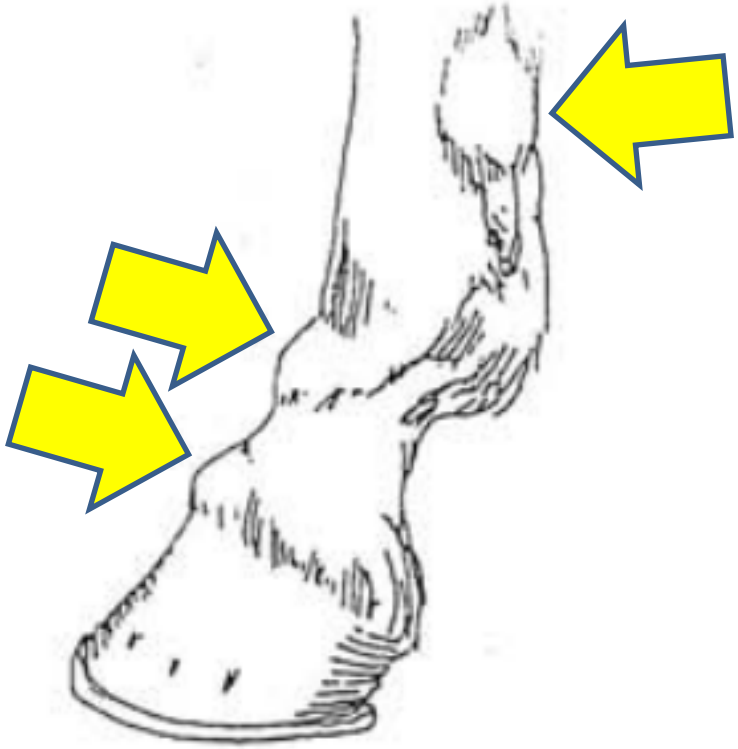

Identify these blemishes.

A. Sidebone

B. Bone spavin

C. Bucked shins

D. Ringbone

NC Introductory Horse Judging Manual Figure 4C

4.

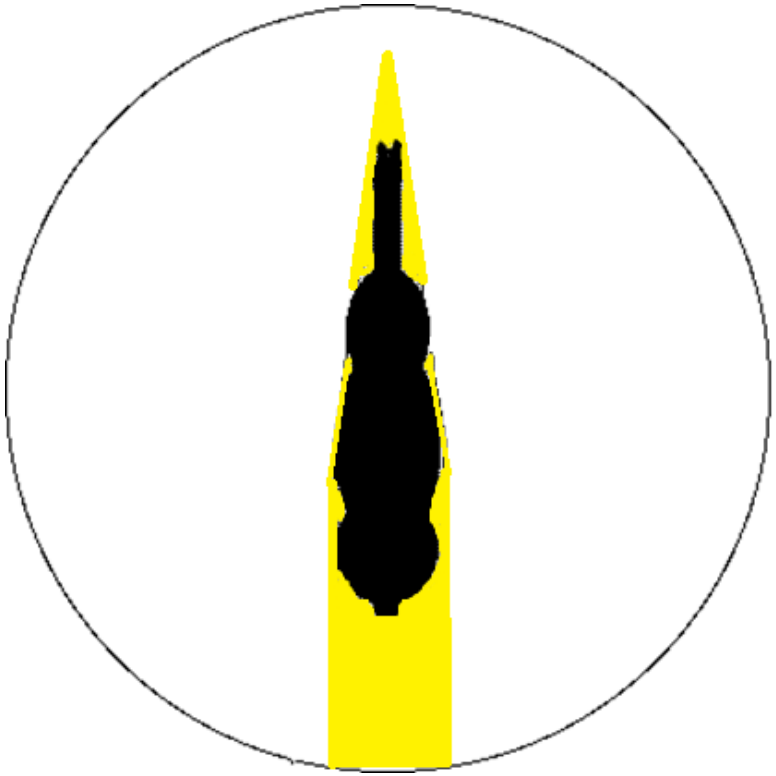

The area shaded **yellow** represents which of the following regarding a horse's vision?

By Montanabw (Own work) [Public domain], via Wikimedia Commons

A. Monocular Vision
B. Binocular Vision
C. Blind spot
D. Total Range of vision

5.

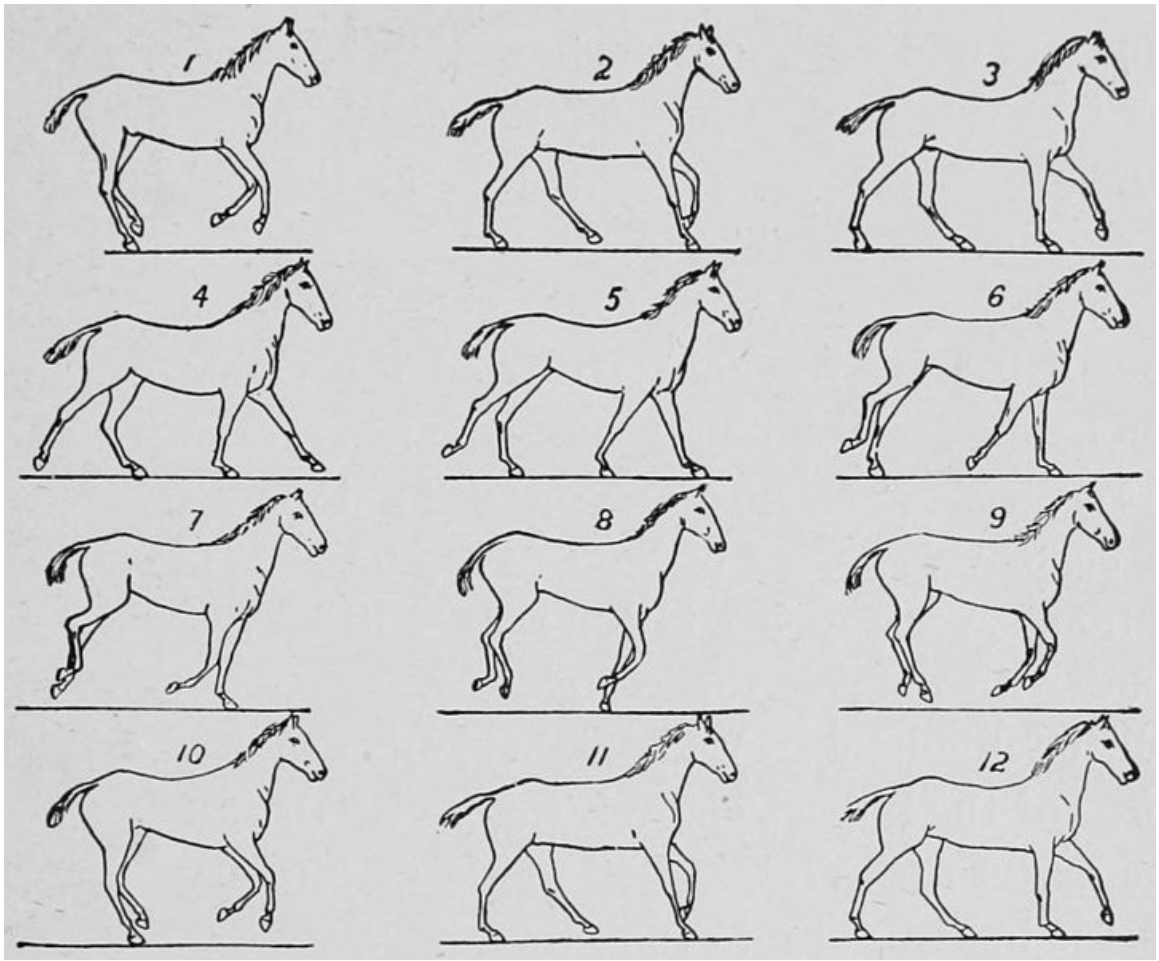

These pictures show the footfall pattern of which gait?

A. Canter
B. Trot
C. Walk
D. Gallop

Eadweard Muybridge [Public domain or Public domain], via Wikimedia Commons

6.

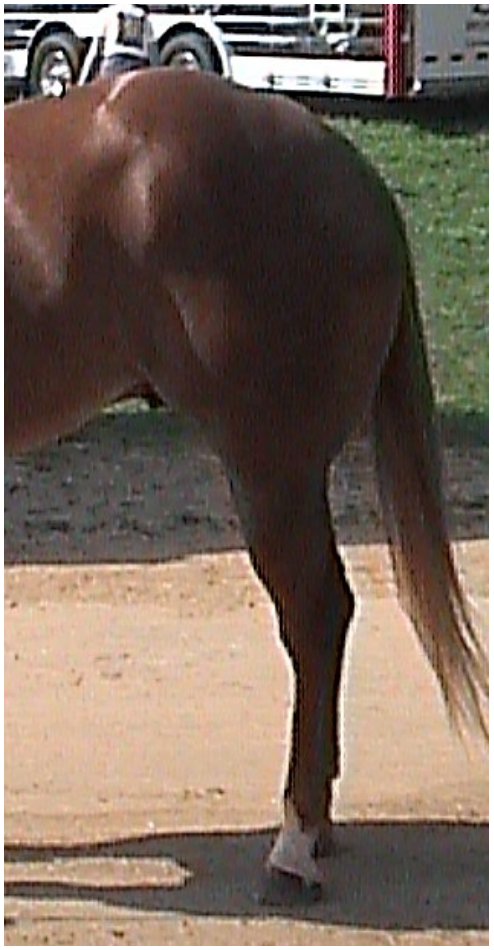

Which term describes the structural deviation shown?

Image by Lori Stroud

A. Sickle hocked
B. Posty legged
C. Camped under
D. Bow legged

7.

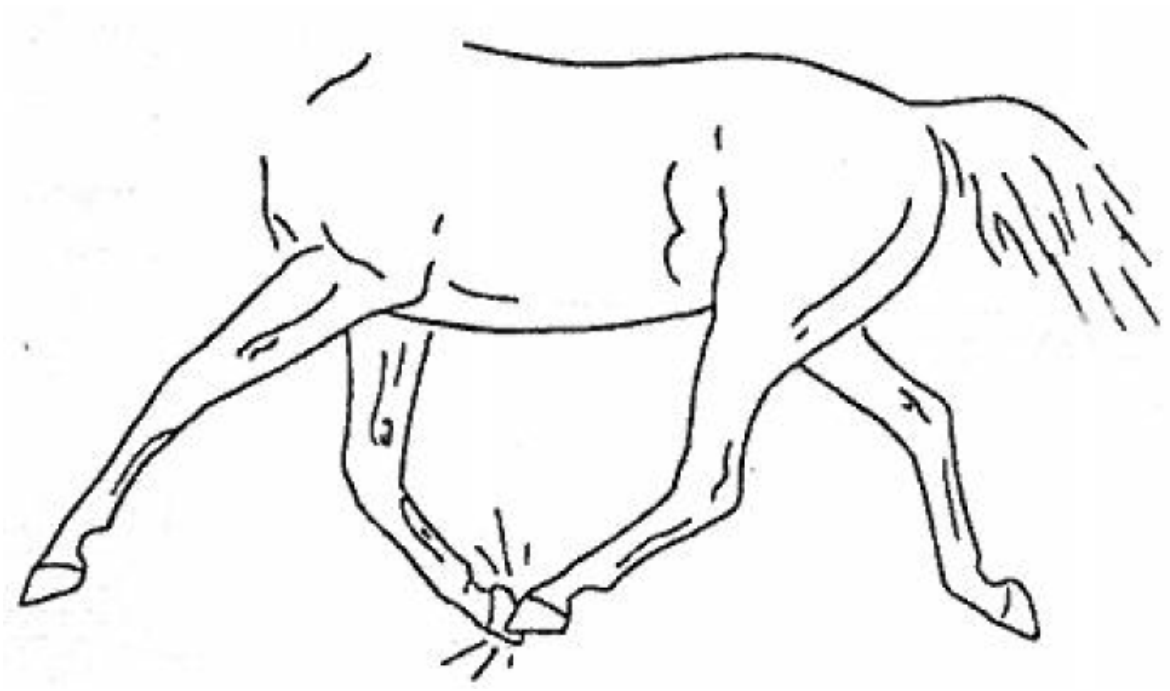

Identify the way of going defect shown.

A. Speedycutting
B. Scalping
C. Forging
D. Cross firing

Dictionary of Equine Terms p. 73

8.

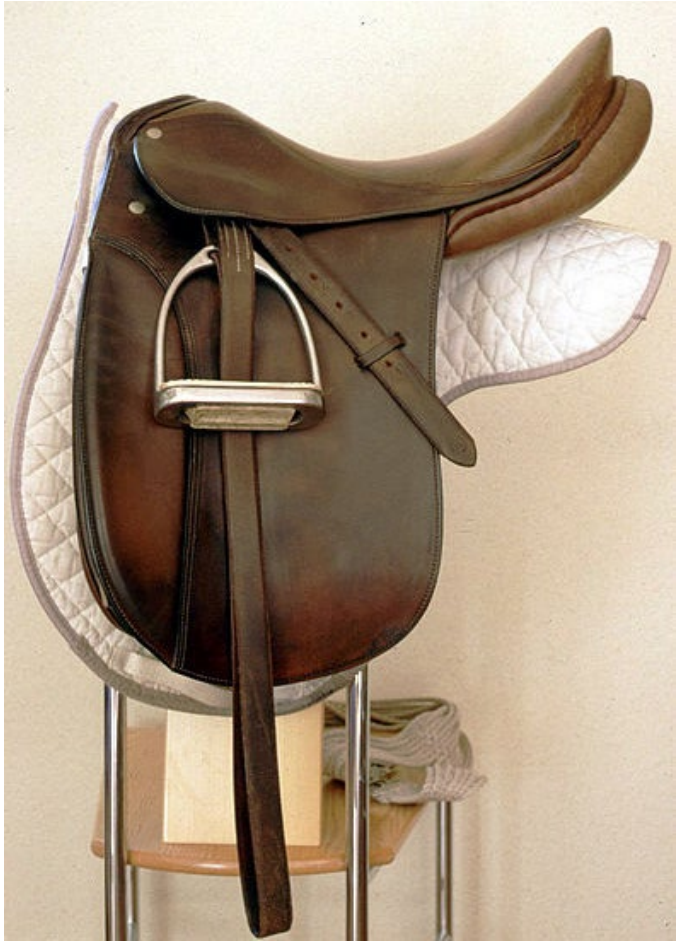

Identify this type of saddle.

By Thyl Engelhardt (Thyl at German Wikipedia) (photo by Thyl Engelhardt) [GFDL (http://www.gnu.org/copyleft/fdl.html)], via Wikimedia Commons

A. Jumping

B. Cutback

C. Dressage

D. All purpose

9.

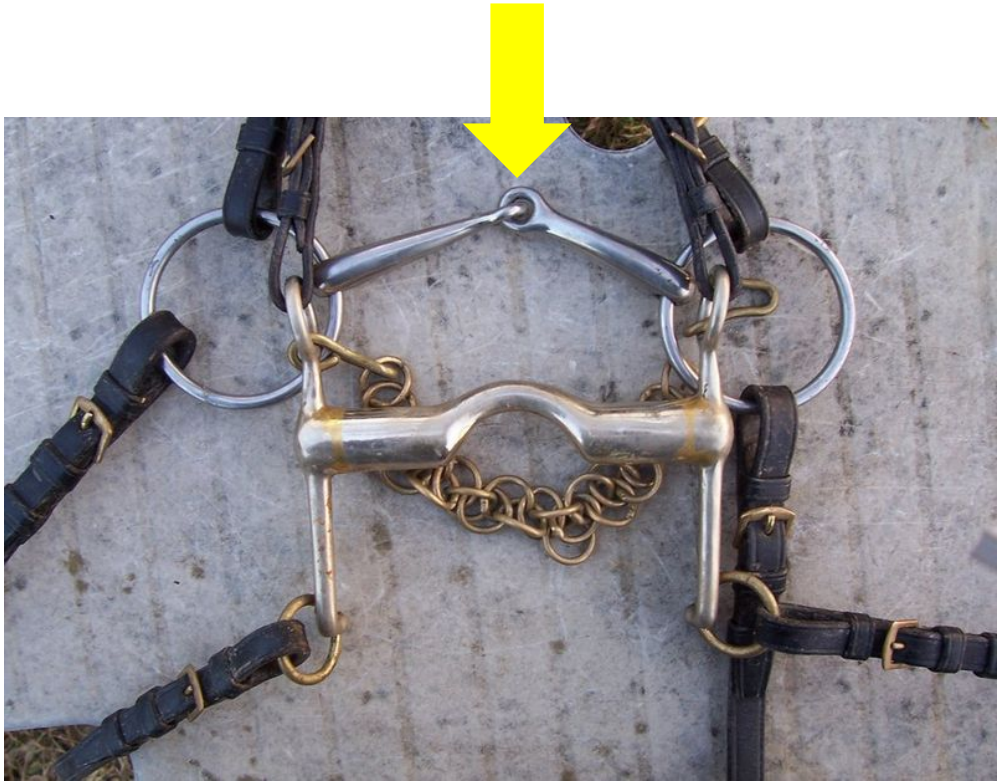

Name the bit the yellow arrow is pointing to.

A. Curb
B. Weymouth
C. Eggbutt
D. Bridoon

By Alex brollo (Own work) [CC BY-SA 4.0 (http://creativecommons.org/licenses/by-sa/4.0)],
via Wikimedia Commons

10.

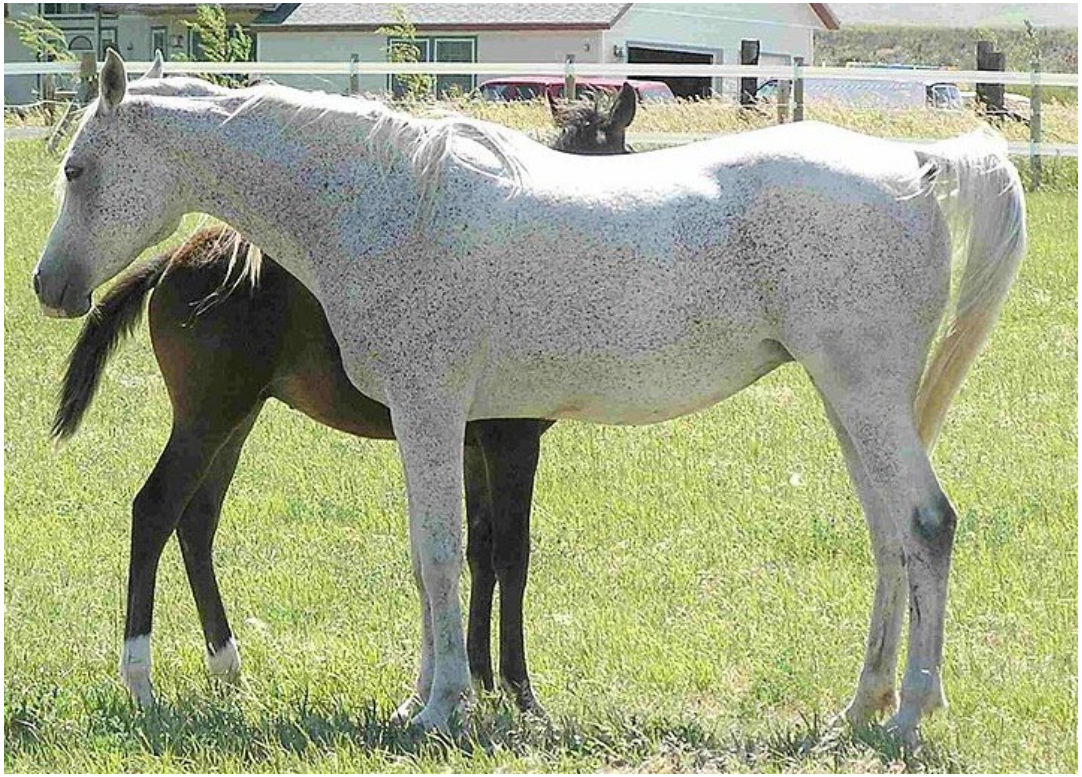

Which term best describes the mare’s coat color?

A. Flea-bitten gray
B. Dappled gray
C. Rose gray
D. Leopard gray

By Montanabw (Own work) [CC SA 1.0 (http://creativecommons.org/licenses/sa/1.0/)], via Wikimedia Commons

11.

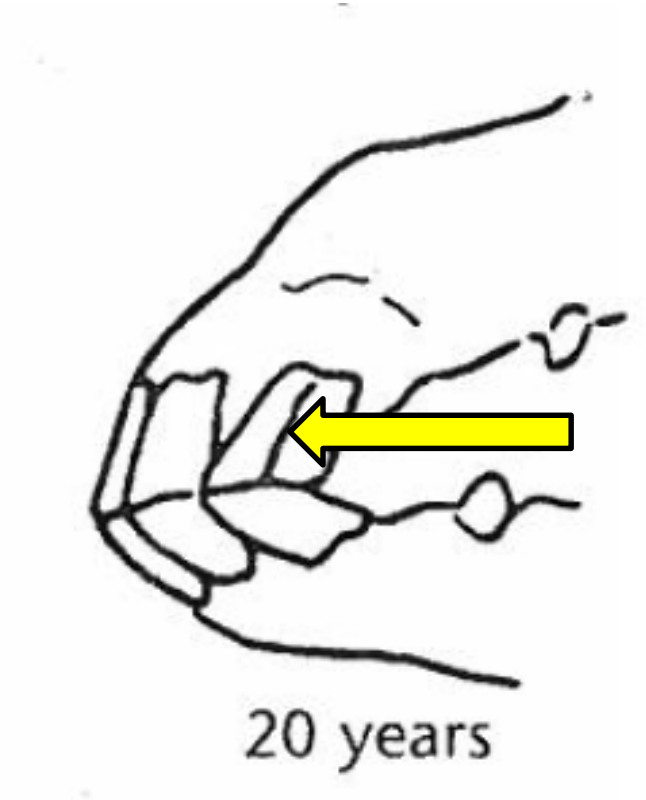

What term describes what the arrow is pointing to?

A. Angle of Incidence
B. Galvayne's Groove
C. Bishoping
D. Wavemouth

Dictionary of Equine Terms p. 118

12.

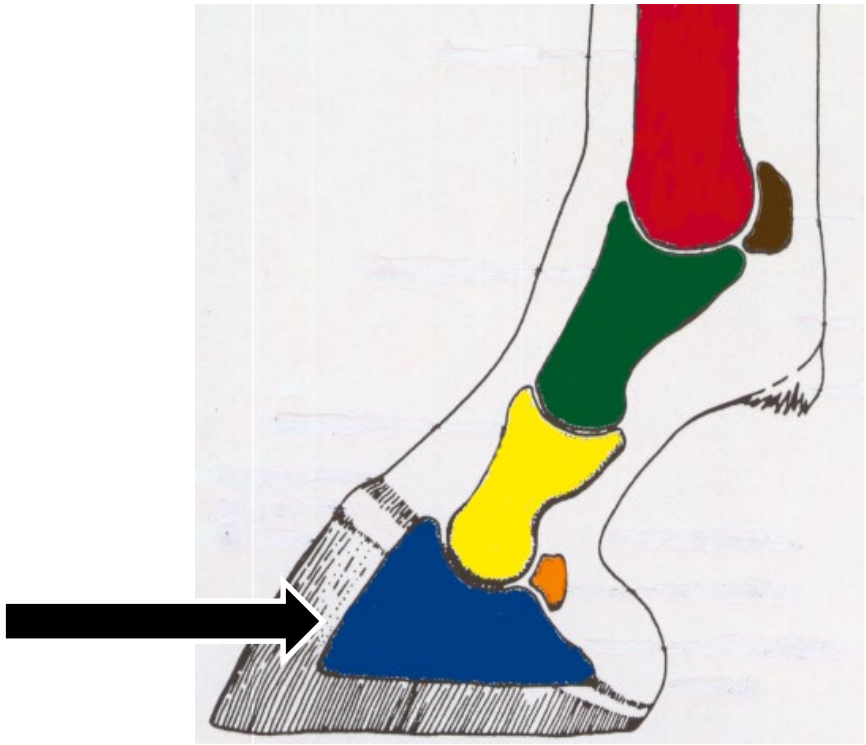

The bone colored blue is the:

A. Long pastern

B. Navicular

C. Cannon

D. Coffin

13.

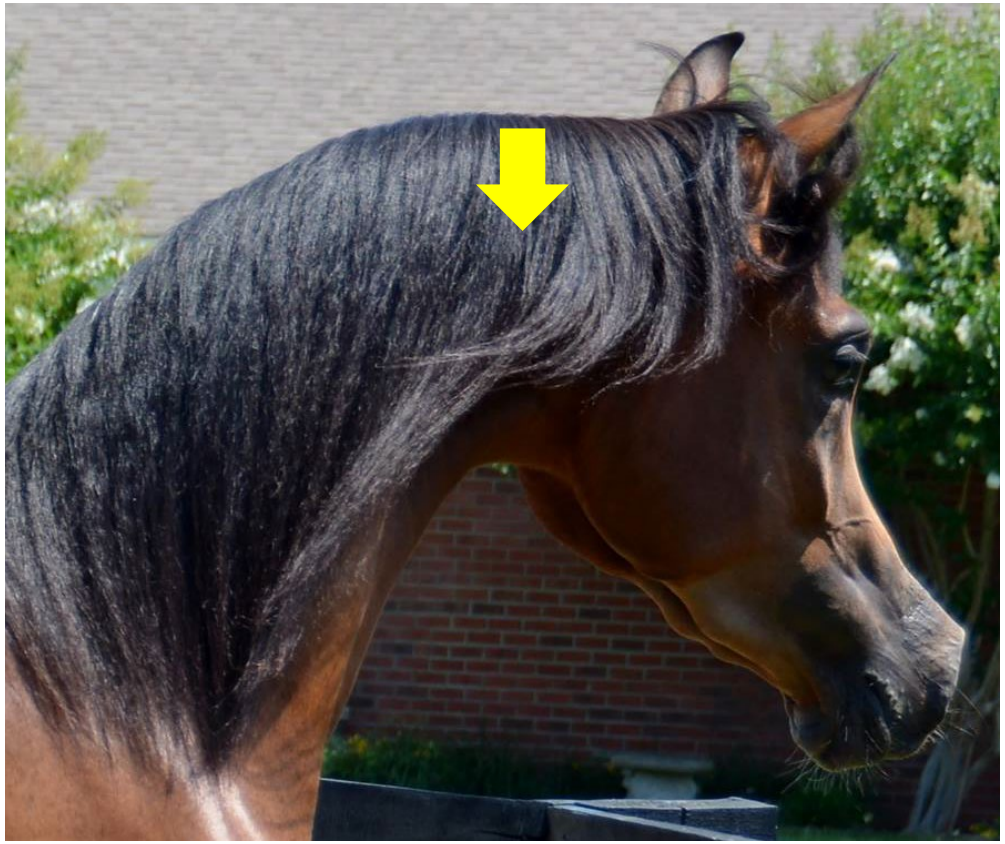

What is the term for the area in which the arrow is pointing?

Image by Amy Caraway

A. Poll
B. Jibah
C. Mitbah
D. Crest

14.

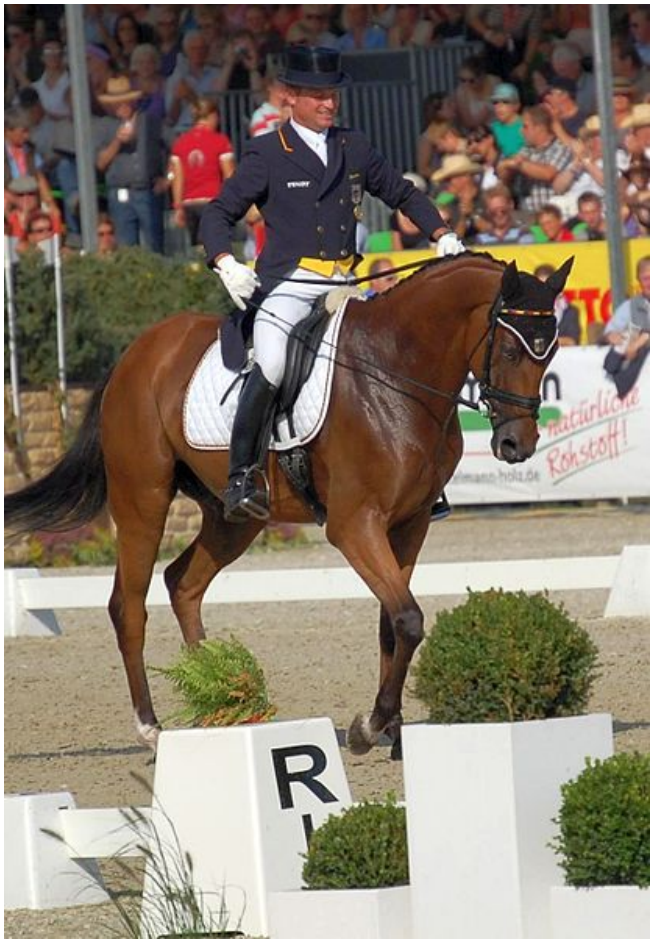

What riding discipline is being shown?

A. Horsemanship
B. Dressage
C. Equitation
D. Liberty

By Steinfurth (Nordlicht8) (Own work) [CC BY-SA 3.0 (http://creativecommons.org/licenses/by-sa/3.0)], via Wikimedia Commons

15.

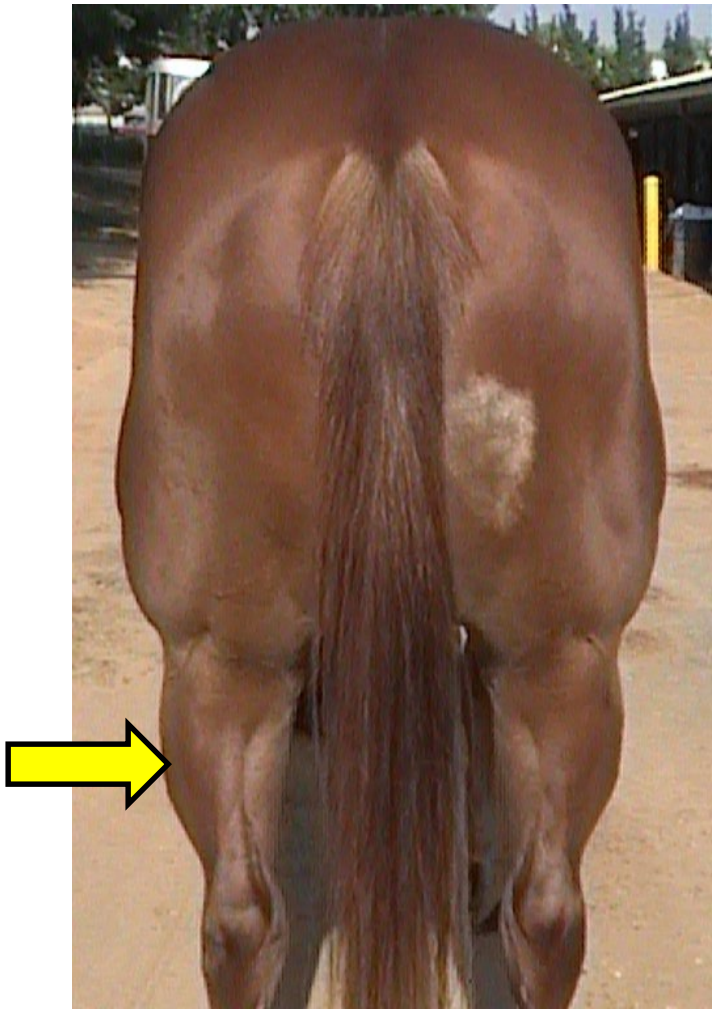

Name the part with the arrow is pointing to.

Image by Lori Stroud

A. Stifle
B. Biceps
C. Hock
D. Gaskin

16.

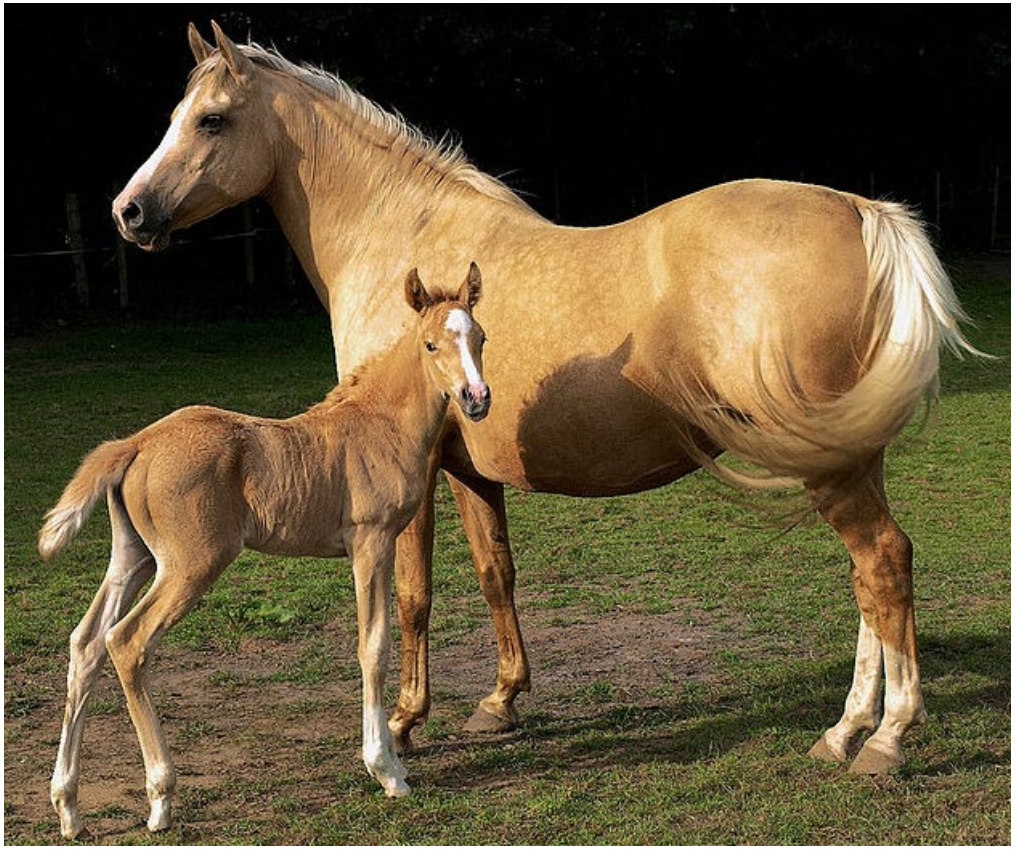

This color is a dilution of which coat color?

A. Crème
B. Bay
C. Chestnut
D. Brown

By (a friend of) Kvetina-Marie (flickr.com) [CC BY 2.0 (http://creativecommons.org/licenses/by/2.0)], via Wikimedia Commons

17.

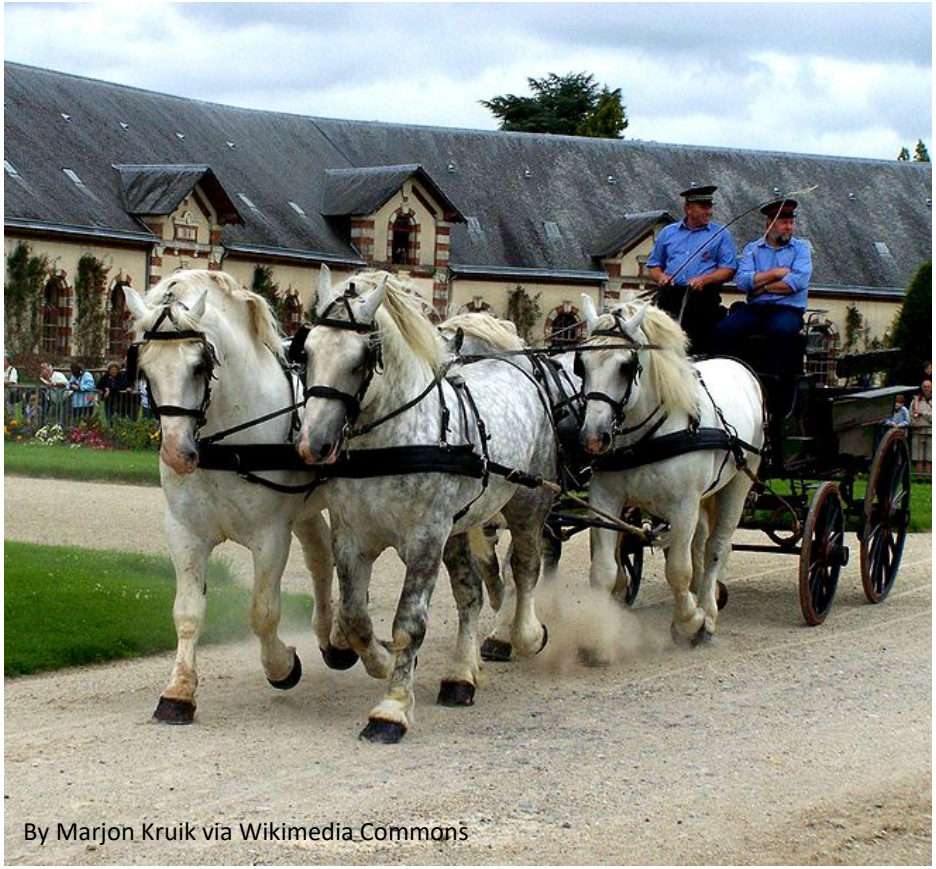

What is the native country of this breed?

By Marjon Kruik via Wikimedia Commons

A. France
B. England
C. Germany
D. United States

18.

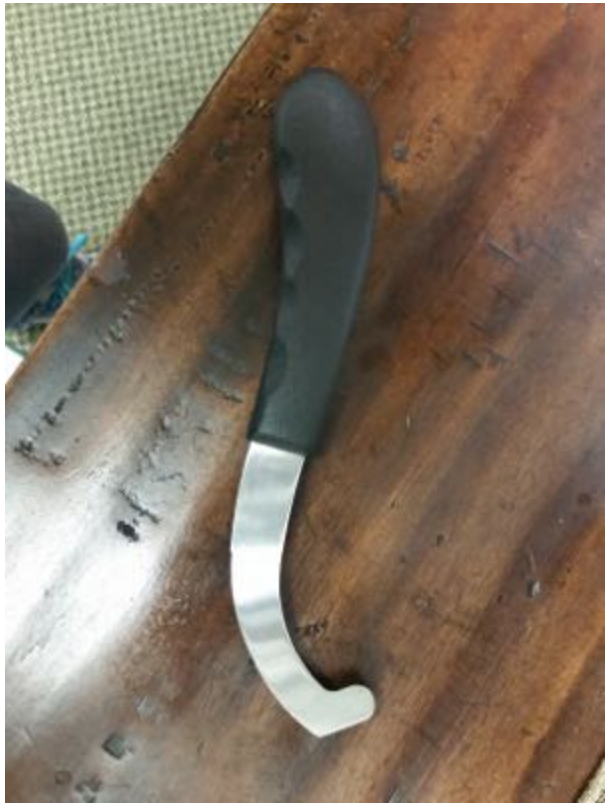

This tool would be used for the removal of what?

A. Hoof thrush
B. Bot eggs
C. Enamel points
D. Mane hair

Image from: https://www.pinterest.com/pin/98938523041607694/ on Pinterest

19.

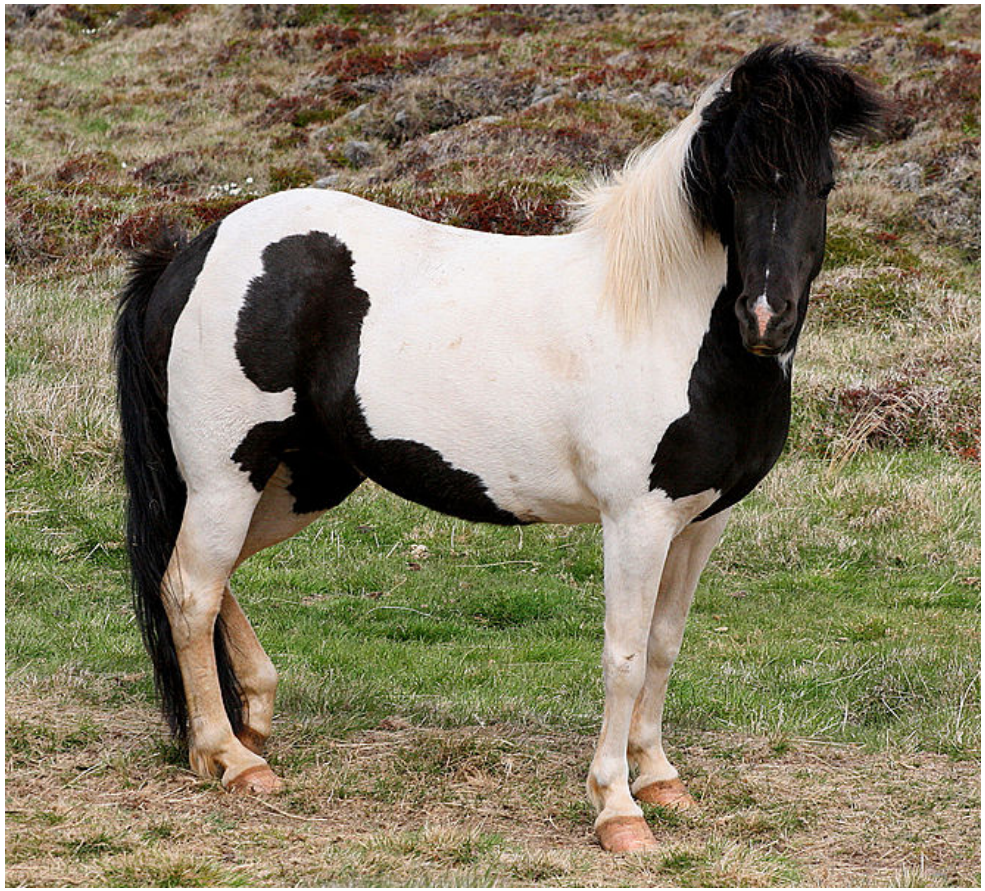

Which term best describes this horse's coat color?

By Elma [CC BY 2.0 (http://creativecommons.org/licenses/by/2.0)], via Wikimedia Commons

A. Piebald
B. Skewbald
C. Ruano
D. Tovero

20.

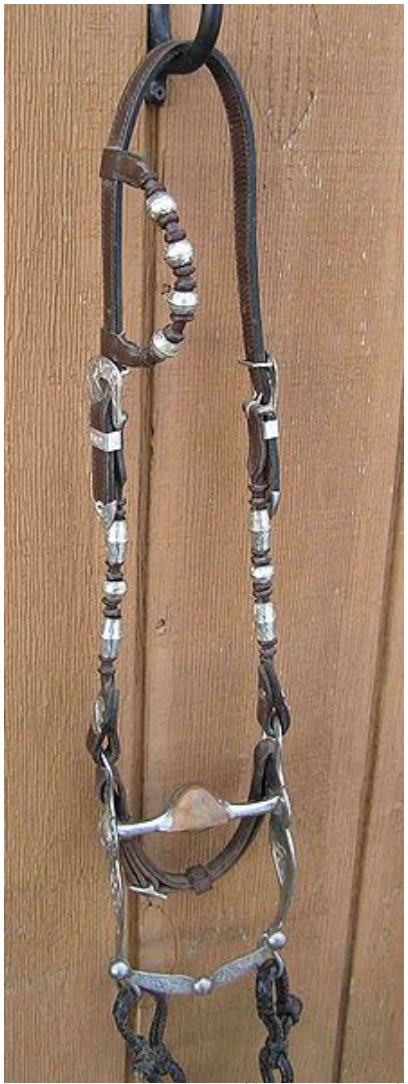

Which term describes this headstall?

A. Slip ear
B. Conventional
C. Mecate
D. Split ear

By Montanabw (Own work) [GFDL (http://www.gnu.org/copyleft/fdl.html), CC-BY-SA-3.0 (http://creativecommons.org/licenses/by-sa/3.0/) or CC BY-SA 2.5-2.0-1.0 (http://creativecommons.org/licenses/by-sa/2.5-2.0-1.0)], via Wikimedia Commons

21.

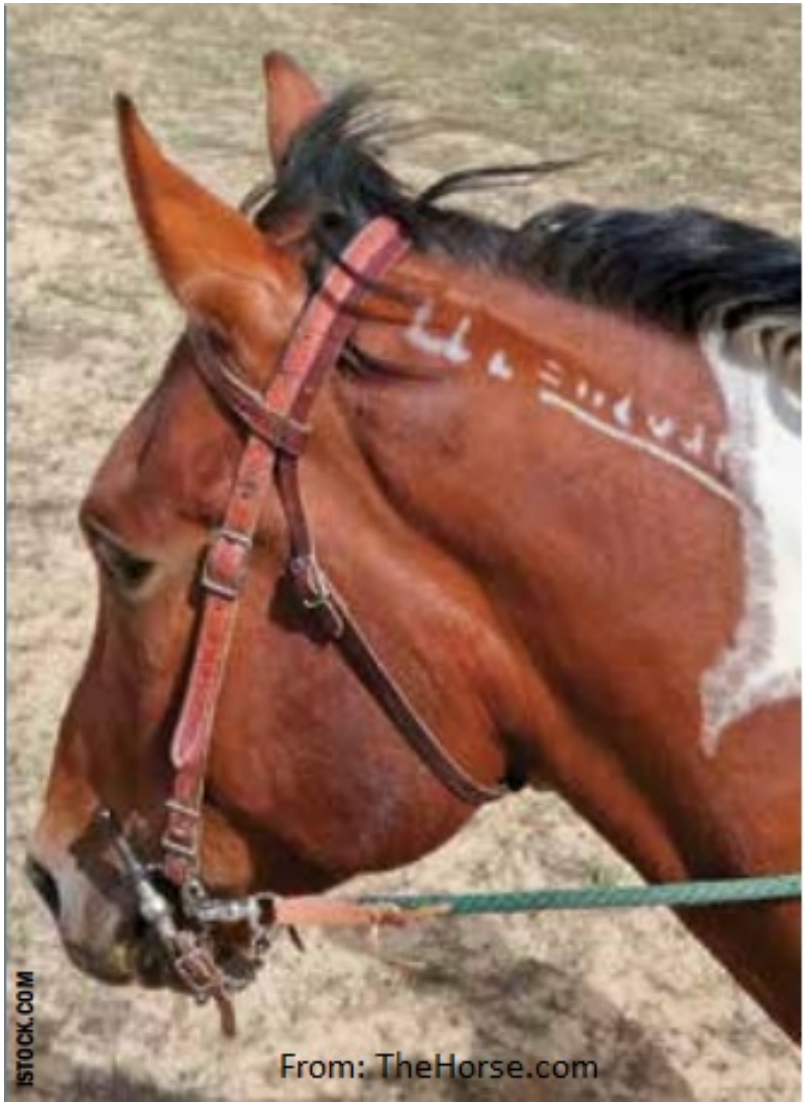

Which term describes this picture?

A. Hot iron brand
B. Pin fire brand
C. Cool iron brand
D. Freeze brand

22.

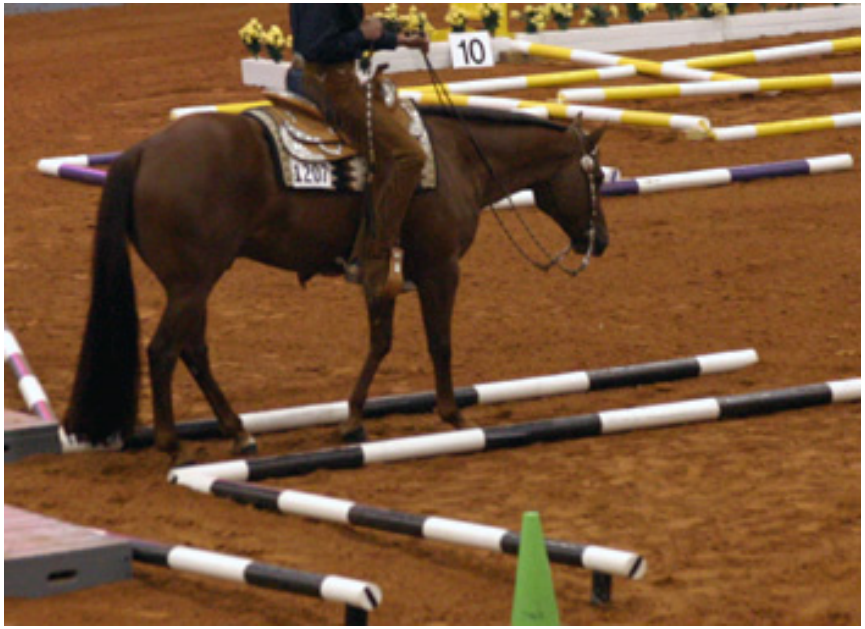

Which class is pictured?

Image from: http://americashorsedaily.com/wp-content/uploads/back-thru1.jpg

A. Western Dressage
B. Western Riding
C. Ranch Riding
D. Trail

23.

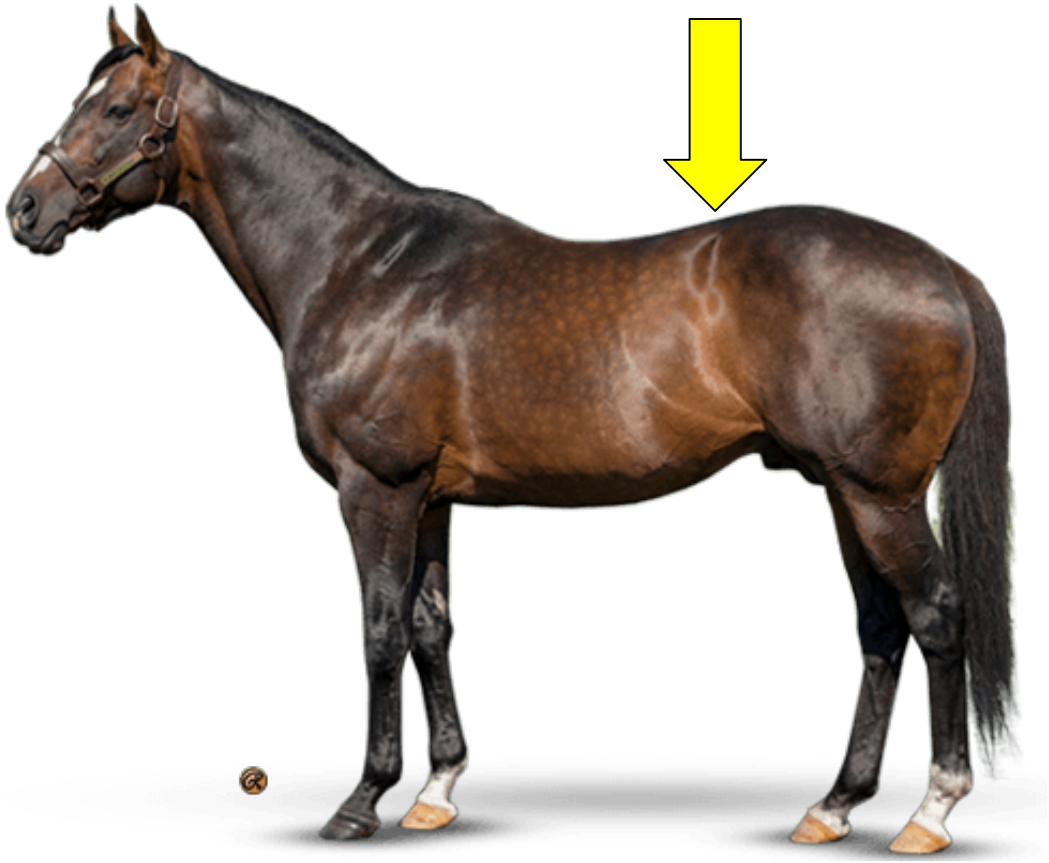

Which part of the horse is the arrow pointing to?

Photo courtesy of WinStar Farm

A. Back
B. Wither
C. Loin
D. Flank

24.

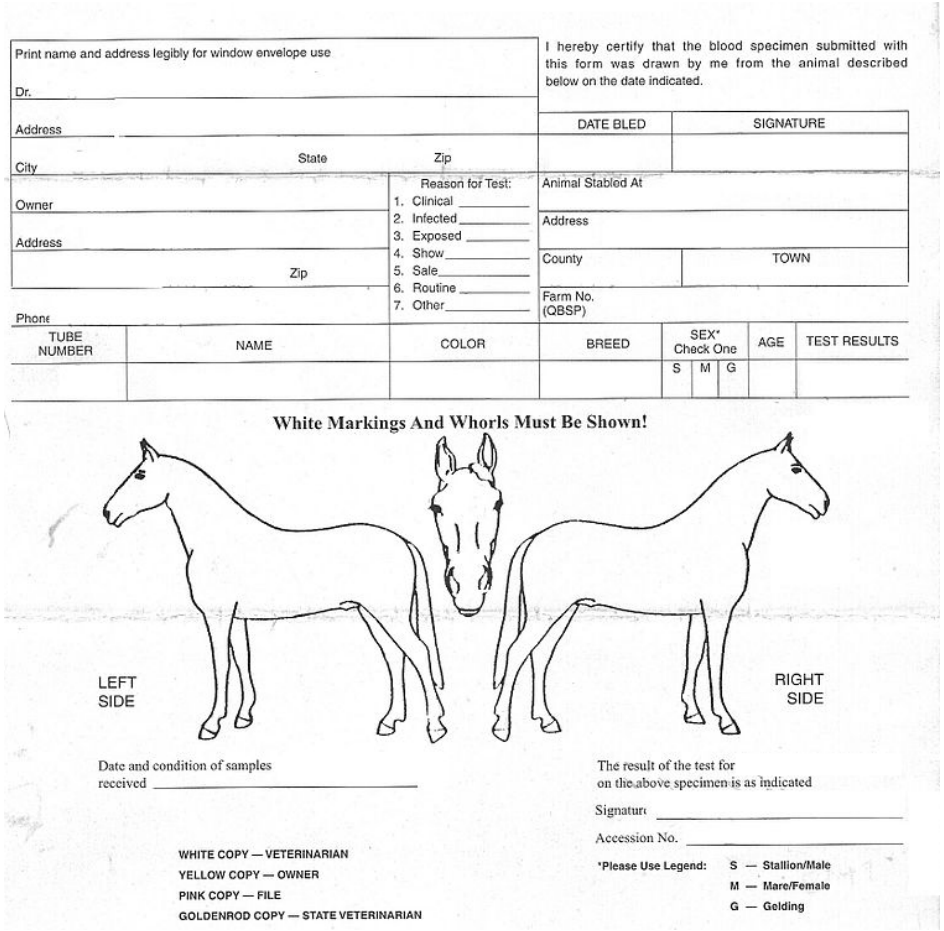

Which statement describes the purpose of this form?

Print name and address legibly for window envelope use

Dr.

Address

City State Zip

Owner

Address

Zip

Phone

Reason for Test:
1. Clinical
2. Infected
3. Exposed
4. Show
5. Sale
6. Routine
7. Other

I hereby certify that the blood specimen submitted with this form was drawn by me from the animal described below on the date indicated.

DATE BLED	SIGNATURE

Animal Stabled At

Address

County TOWN

Farm No. (QBSP)

TUBE NUMBER	NAME	COLOR	BREED	SEX* Check One			AGE	TEST RESULTS
				S	M	G		

White Markings And Whorls Must Be Shown!

LEFT SIDE

RIGHT SIDE

Date and condition of samples received

The result of the test for on the above specimen is as indicated

Signature

Accession No.

WHITE COPY — VETERINARIAN
YELLOW COPY — OWNER
PINK COPY — FILE
GOLDENROD COPY — STATE VETERINARIAN

*Please Use Legend: S — Stallion/Male
M — Mare/Female
G — Gelding

By Eventer (Own work) [Public domain], via Wikimedia Commons

A. Health Certificate
B. Coggins Test
C. Registration Certificate
D. Pre purchase Paperwork

25.

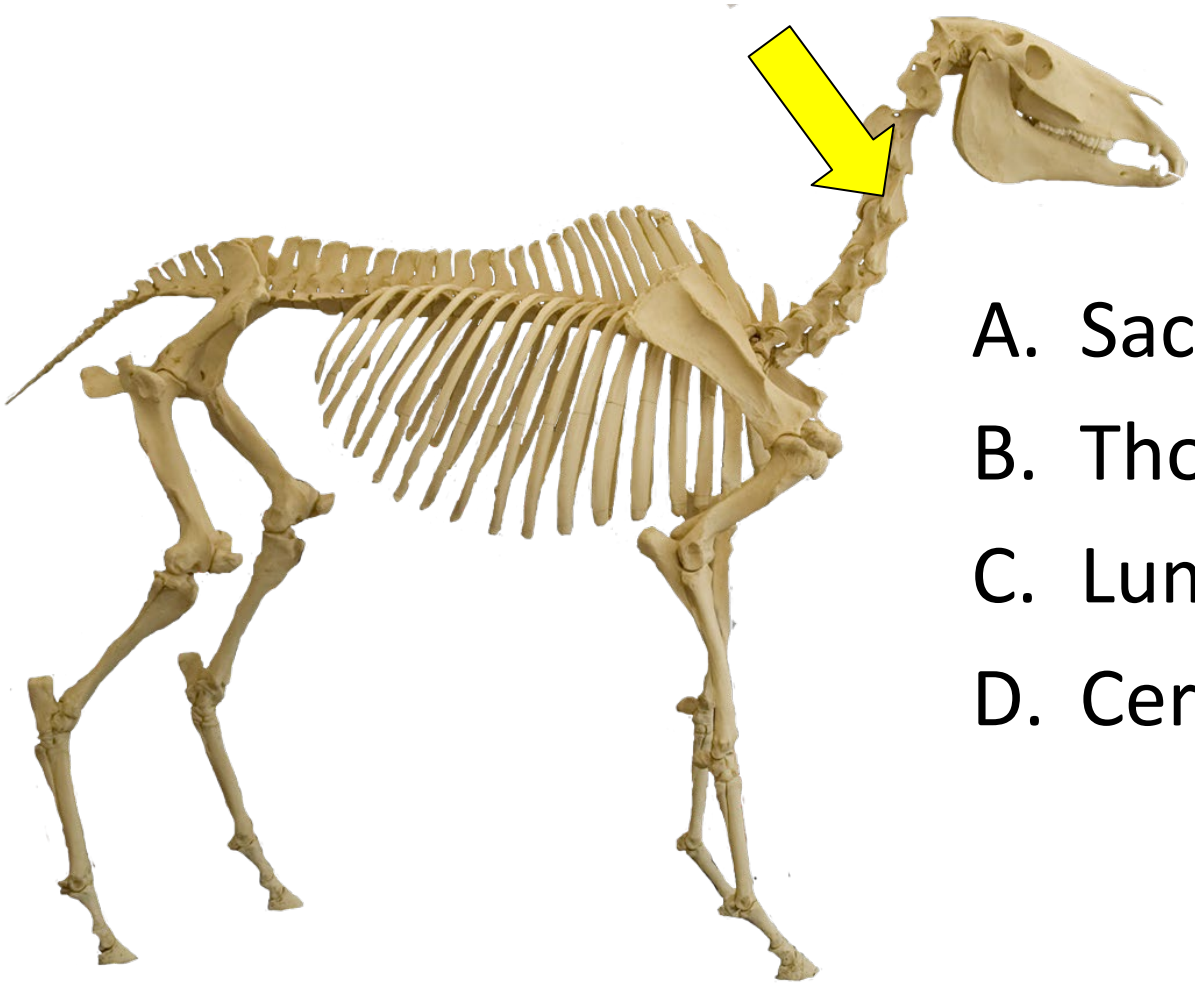

Which region of the spinal column is the arrow pointing to?

A. Sacral
B. Thoracic
C. Lumbar
D. Cervical

Photo courtesy of salsolastock.deviantart.com

2016 State Hippology Junior Division Answer Key

1. C
2. C
3. D
4. C
5. A
6. B
7. D
8. C
9. D
10. A
11. B
12. D
13. C
14. B
15. D
16. C
17. A
18. B
19. A
20. A
21. D
22. D
23. C
24. B
25. D