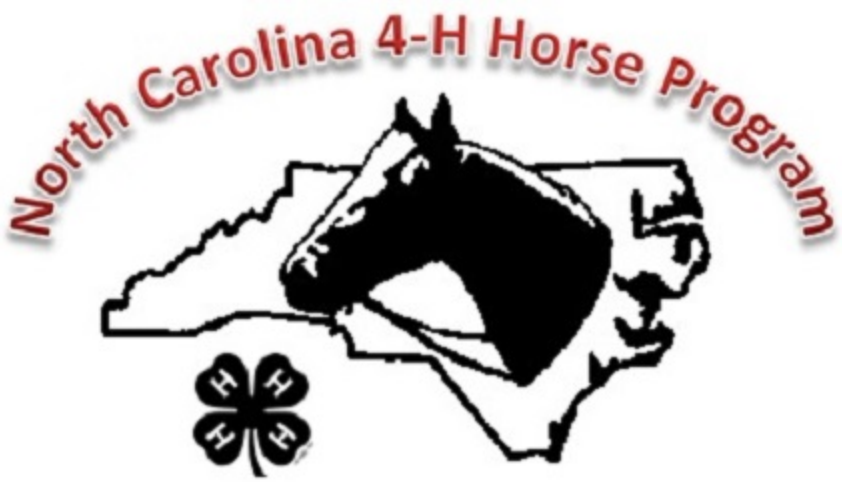

2015 NC 4-H Horse Program State Hippology Contest

Senior Division

March 7, 2015

Bubble in your ID number!

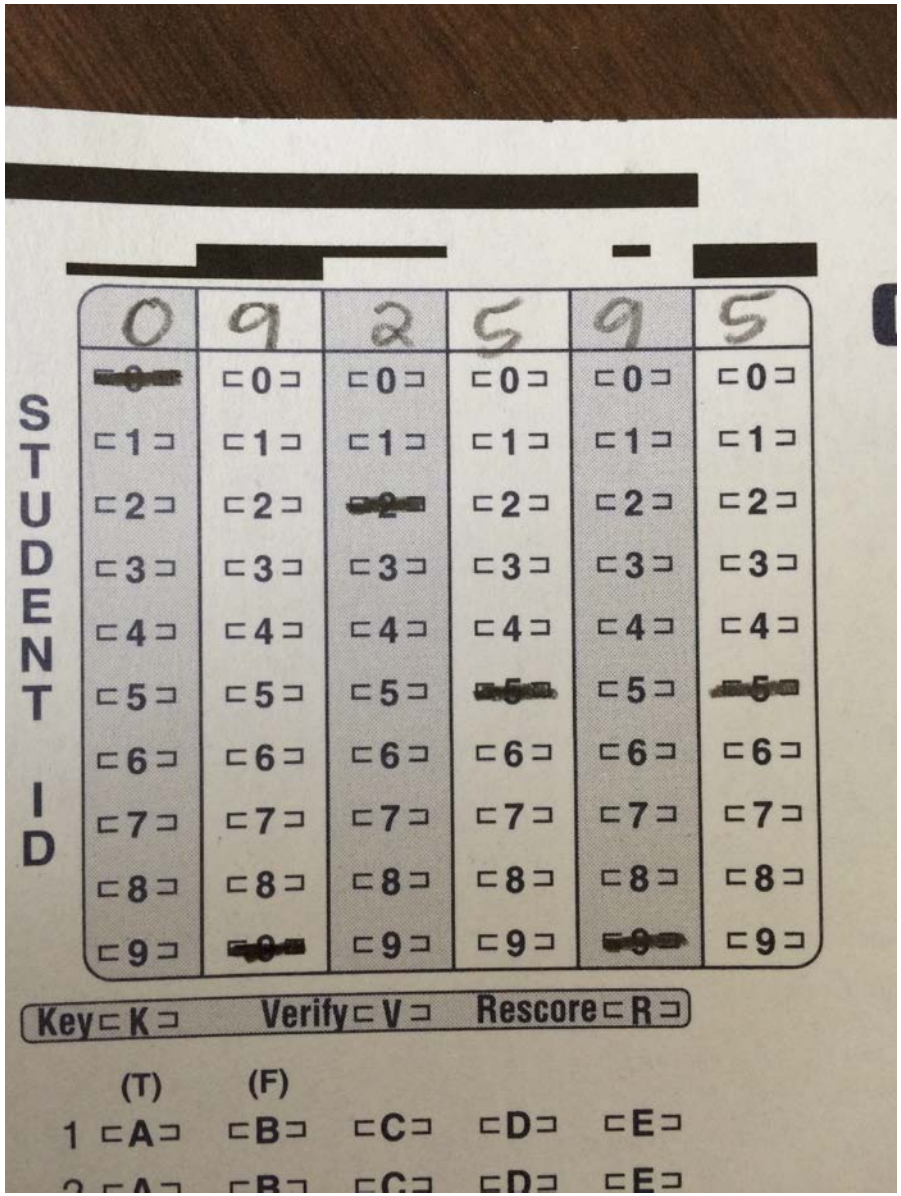

1. Approximately what age is this horse?

A. 7 years old
B. 10 years old
C. 20 years old
D. 25 years old

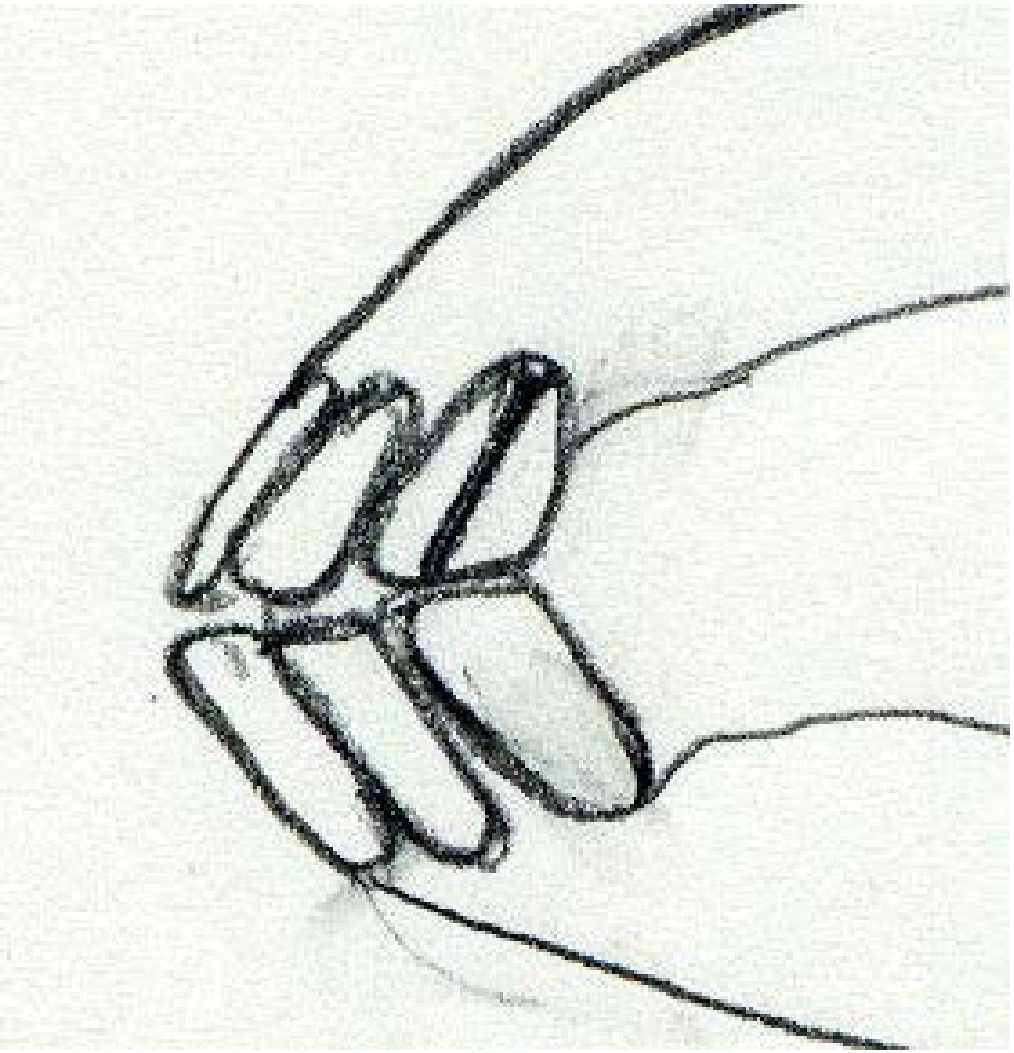

Photo courtesy of Northern Virginia Community College Loudoun Campus

2. At which month of gestation should a pregnant mare receive the first dose of this vaccine?

A. 3 months
B. 5 months
C. 7 months
D. 9 months

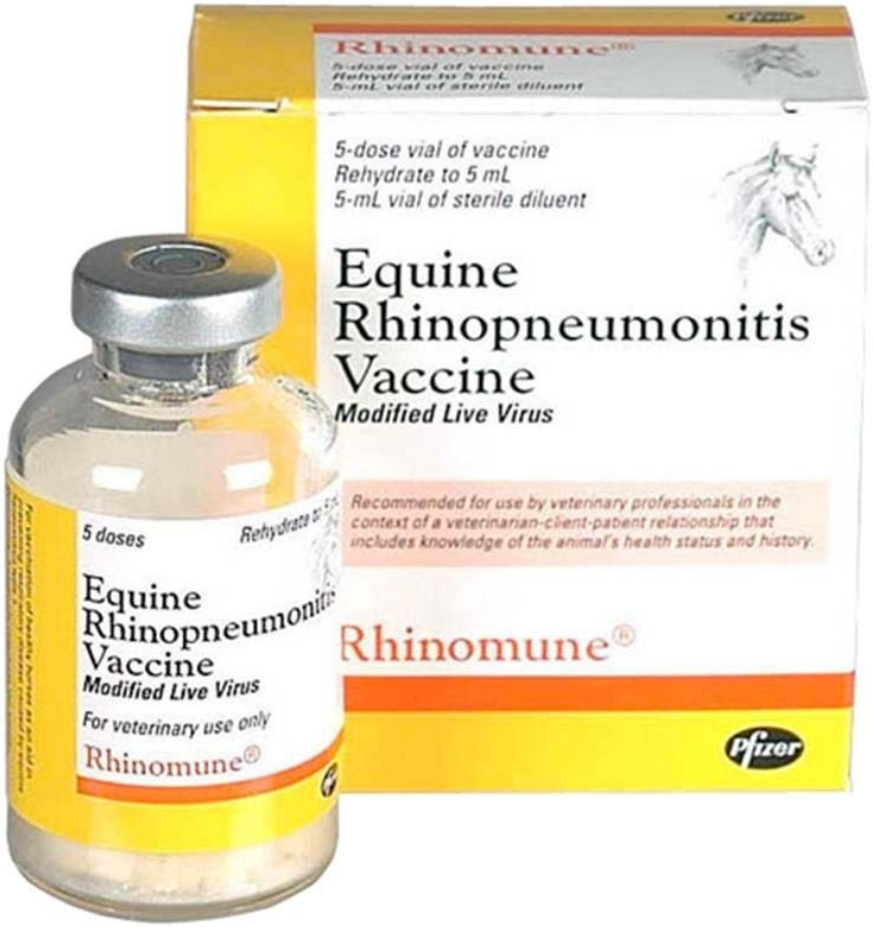

Photo courtesy of Allivet

3. This infection of the withers is caused by what bacterium?

A. Brucella abortus
B. Escherichia coli
C. Salmonella
D. Bacillus anthracis

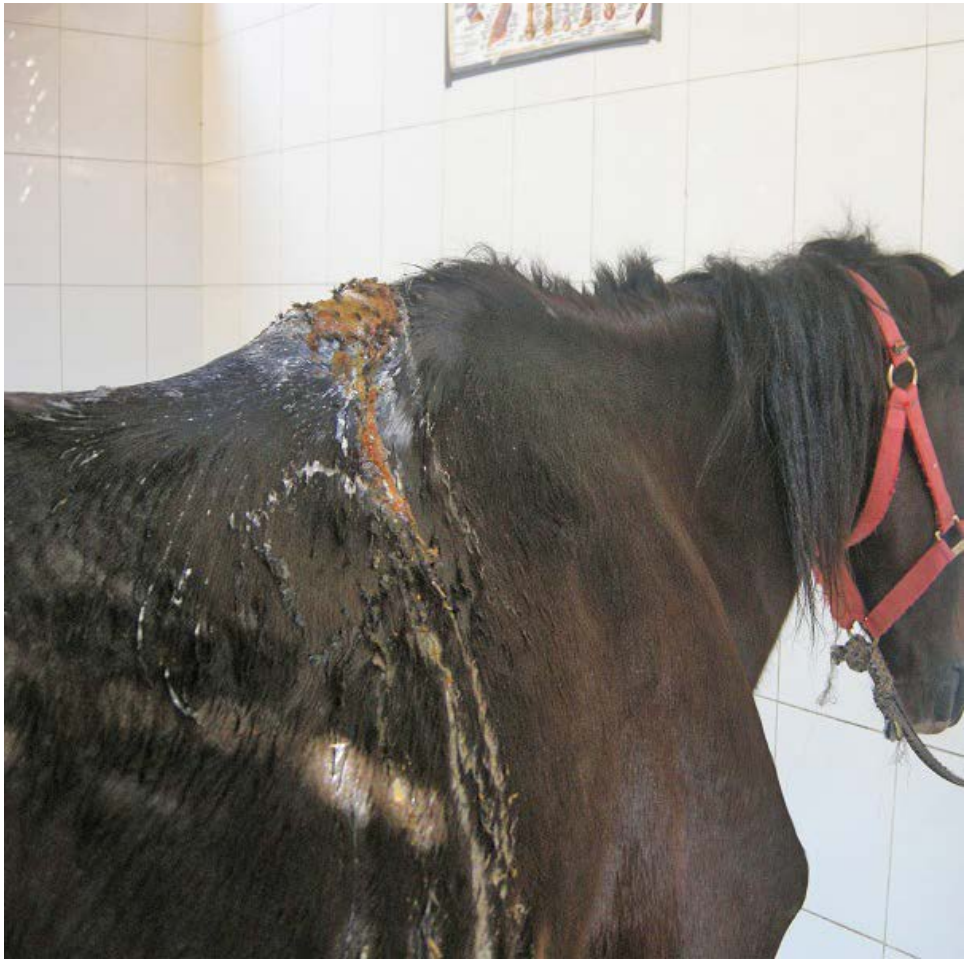

Photo courtesy of Horse DVM

4. This type of noseband, used primarily on racehorses, is known as what?

A. Flash
B. Drop
C. Figure 8
D. Australian Checker

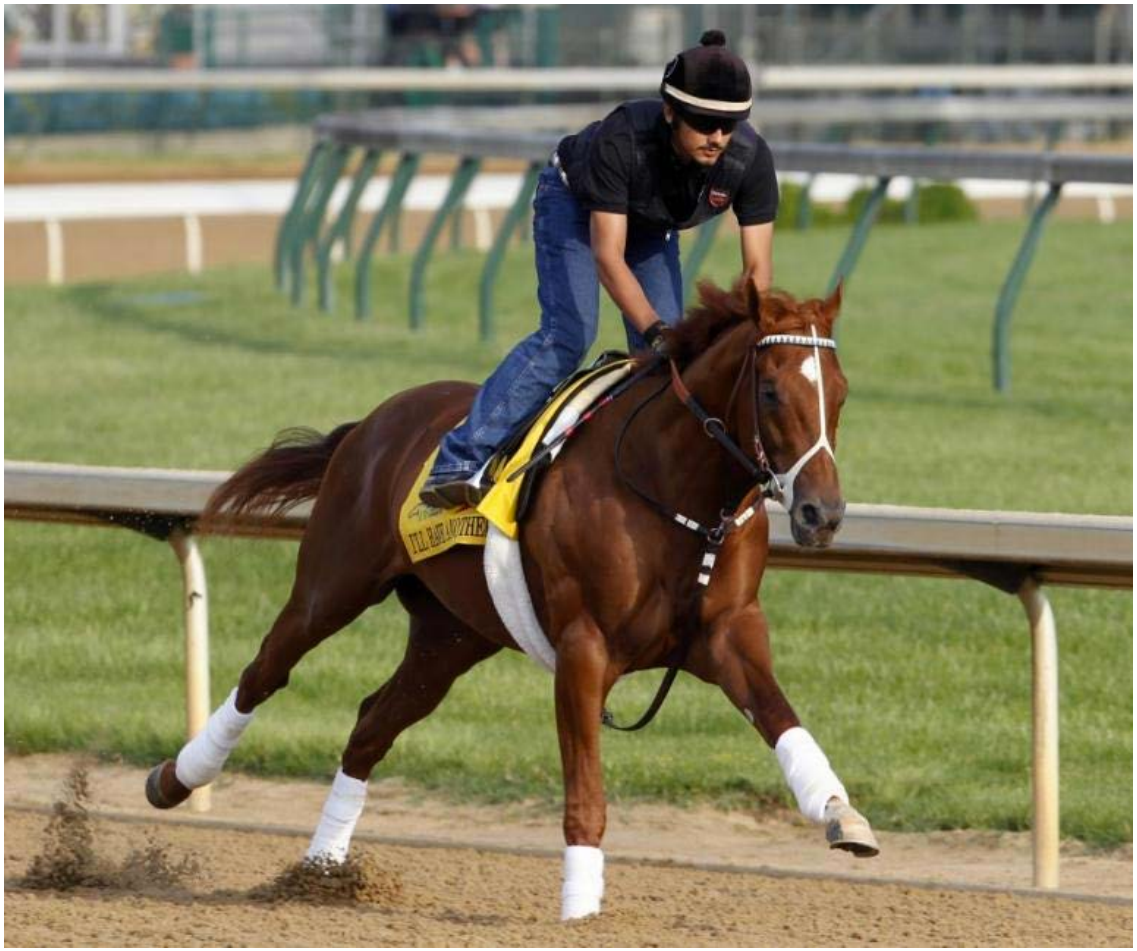

Photo courtesy of Reuters

5. Which type of vertebrae is pictured?

A. Cervical
B. Thoracic
C. Lumbar
D. Sacral

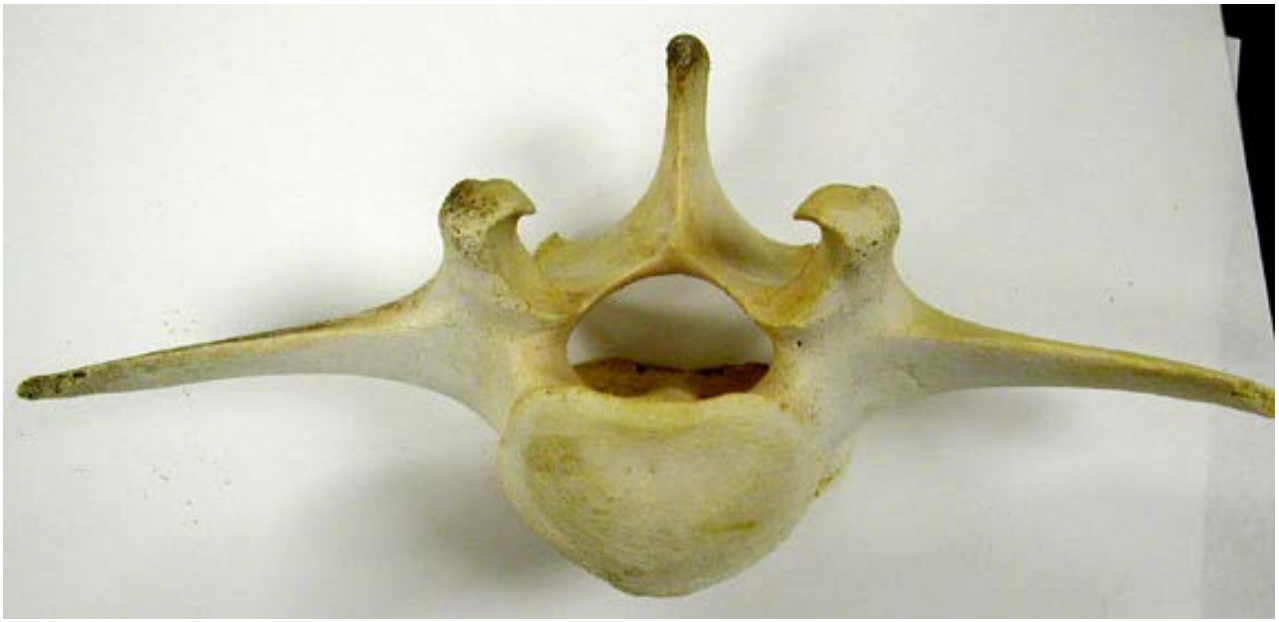

Photo courtesy of University of Washington

6. Name the structure in red, labeled “5.”

A. Pulmonary artery
B. Pulmonary Vein
C. Aorta
D. Vena Cava

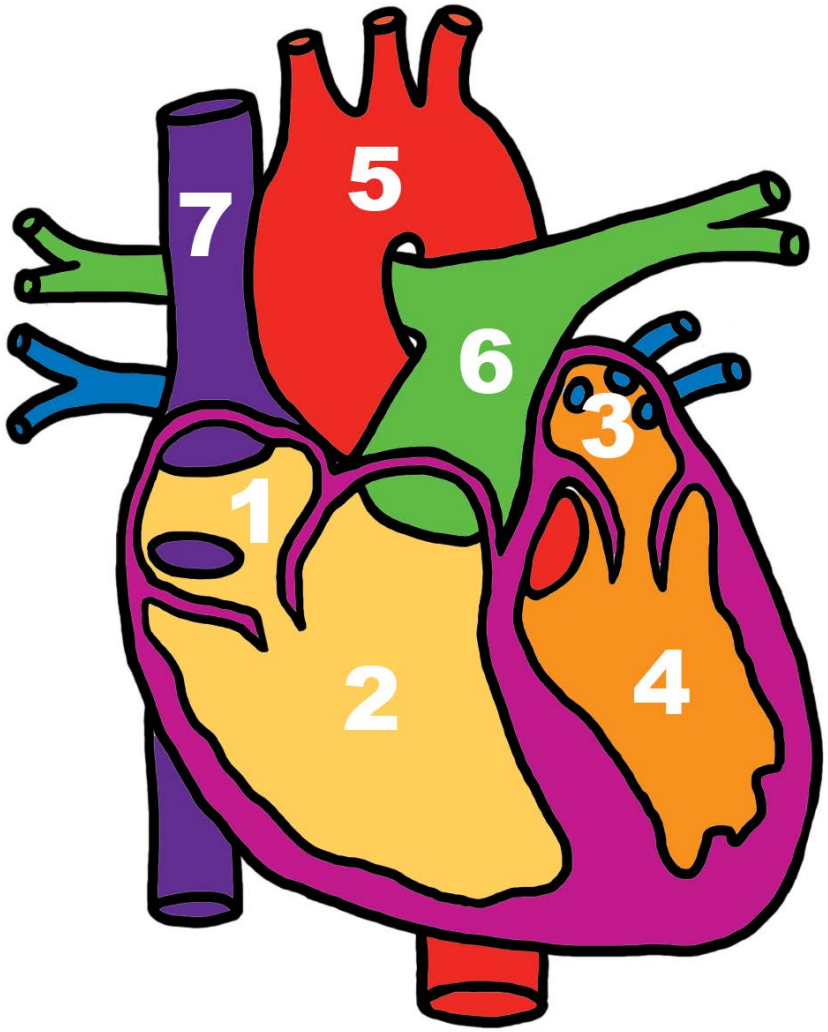

Photo courtesy of ABC Teach

7. Name the structure in orange, labeled “4.”

A. Right atrium
B. Right ventricle
C. Left atrium
D. Left ventricle

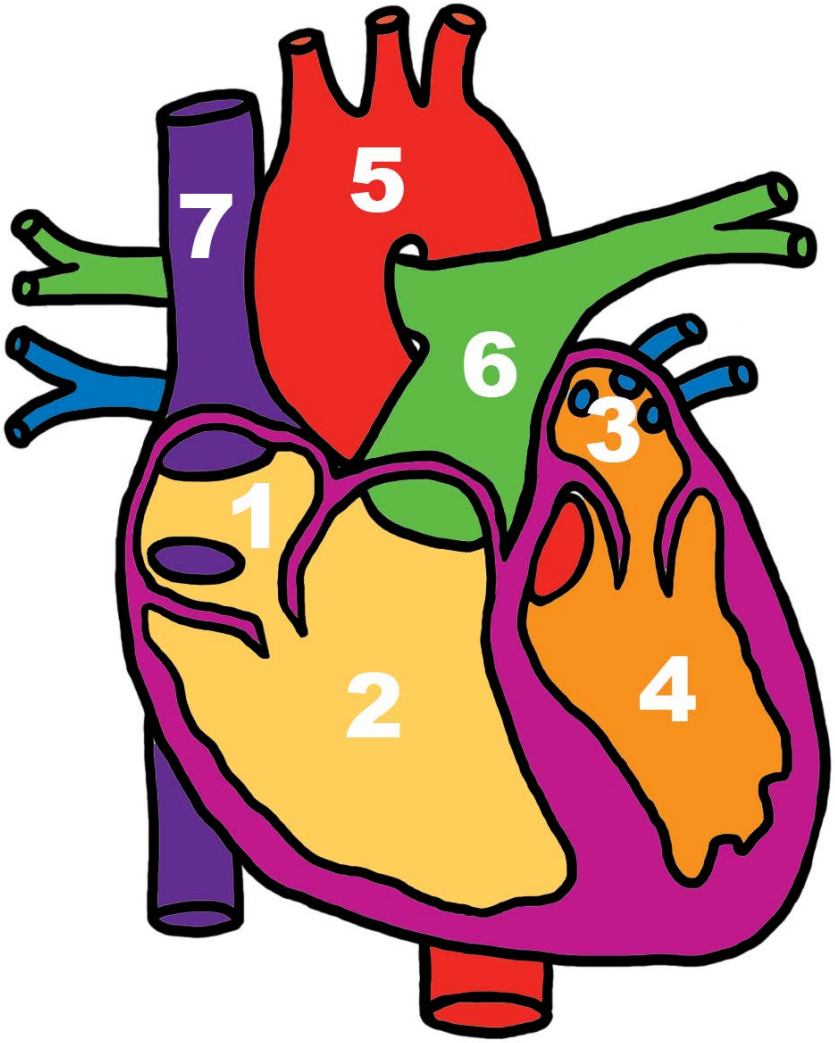

Photo courtesy of ABC Teach

8. The skeleton labeled “B” belonged to which predecessor to Equus?

A. Eohippus
B. Hyracotherium
C. Merychippus
D. Pliohippus

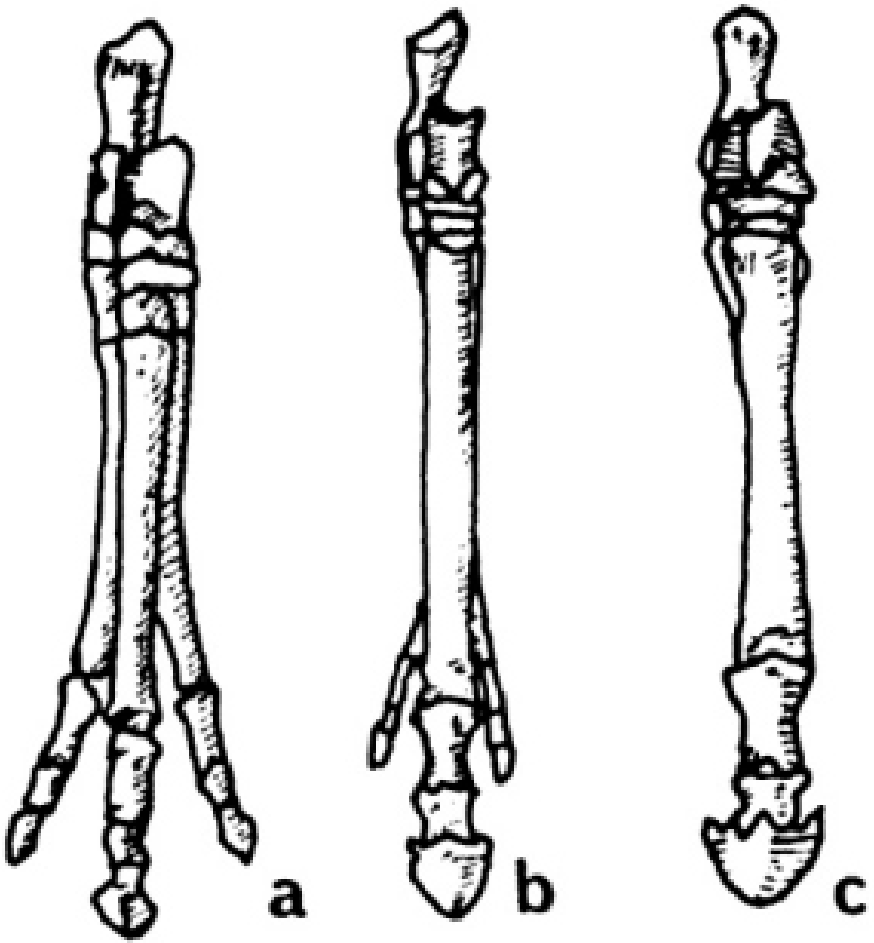

Photo courtesy of The Transition of the Horse Google site

9. Name this French breed that is among the most powerful of all draft breeds.

A. Percheron
B. Selle Francais
C. Ardennais
D. Camargue

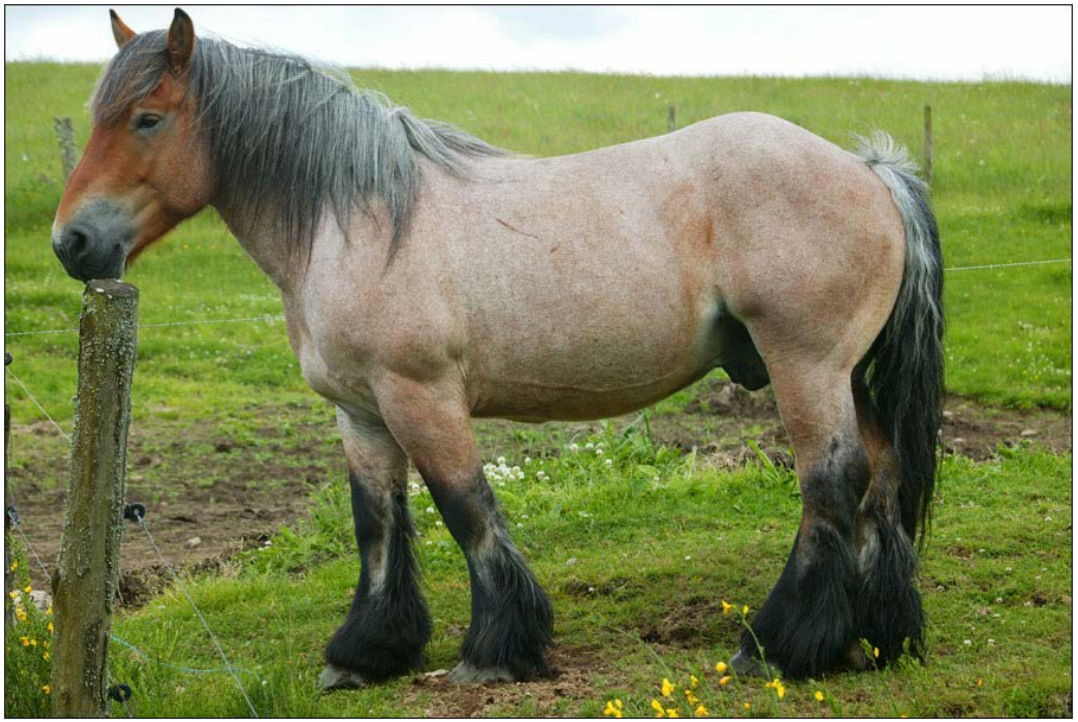

Photo courtesy of Jacques Luce Photography

10. This breeding behavior utilizes which sense?

A. Olfactory
B. Gustatory
C. Tactile
D. Auditory

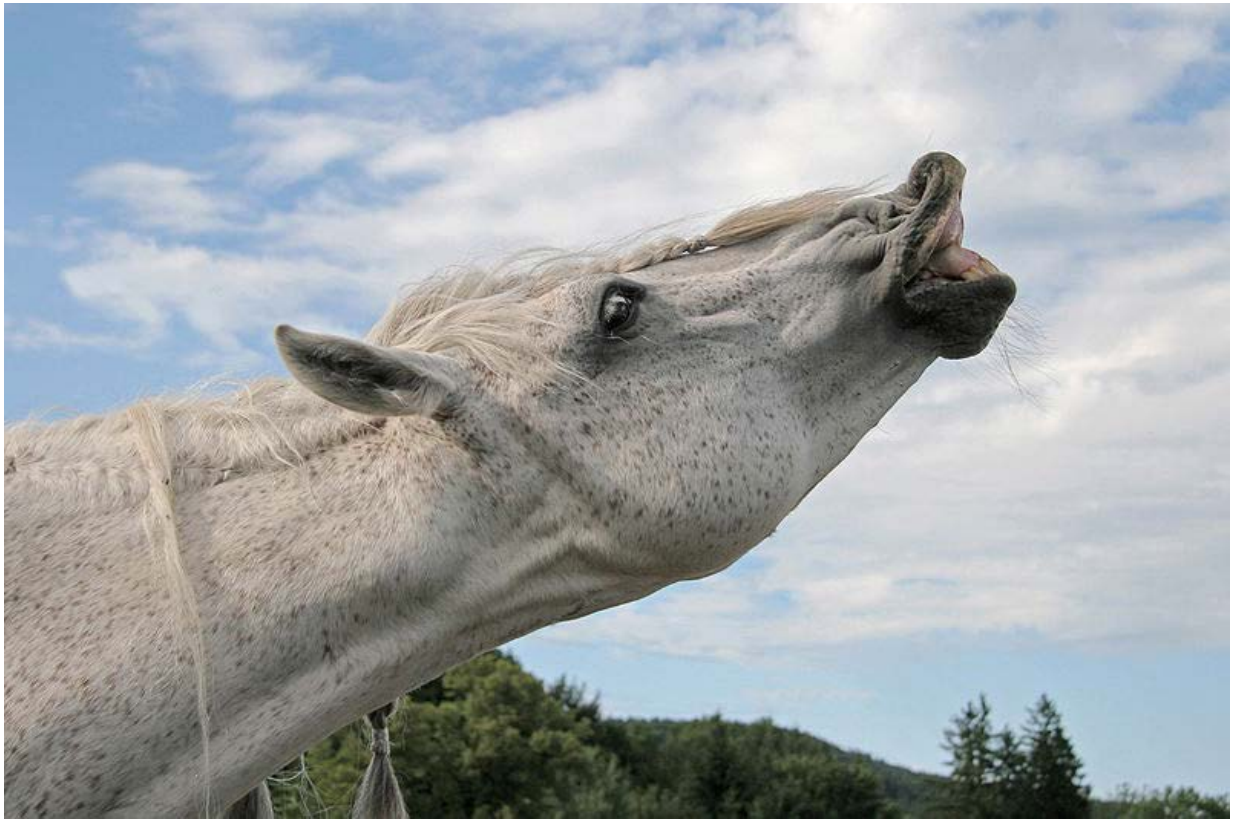

Photo courtesy of Wikimedia Commons

11. A horse's sex chromosomes are circled. What is the genotype and the phenotype of the horse?

A. XX; female
B. XY; male
C. XXXX; female
D. XXYY; male

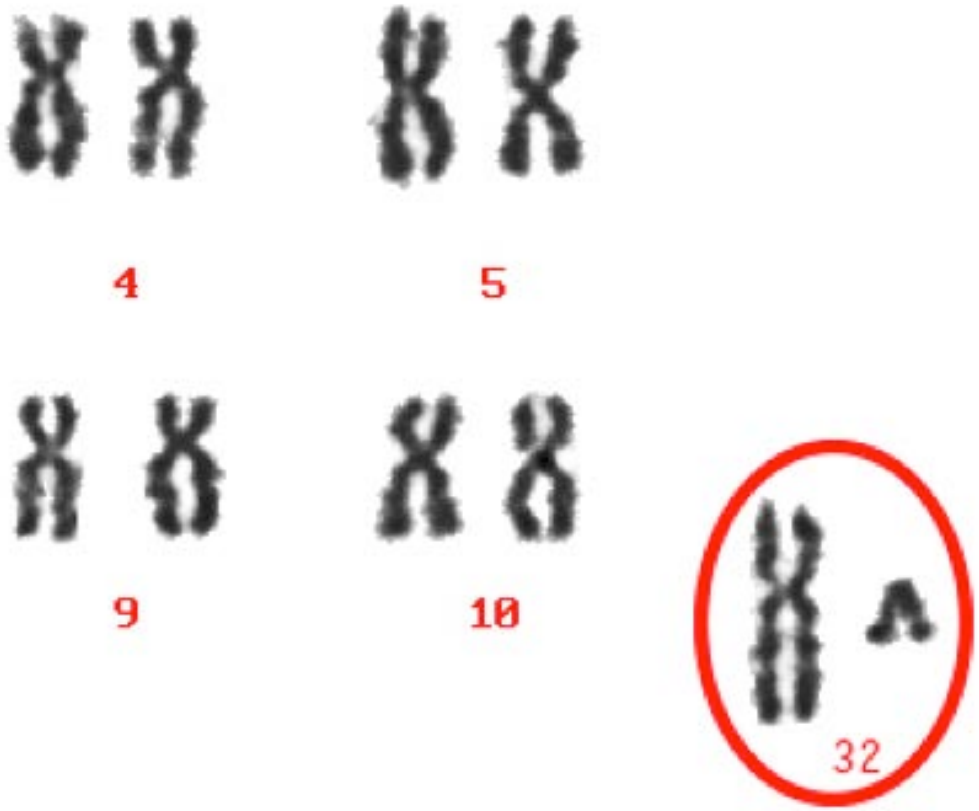

Photo courtesy of CitoZoo

12. What coat pattern is pictured?

A. Frame overo
B. Splashed white
C. Tovero
D. Sabino

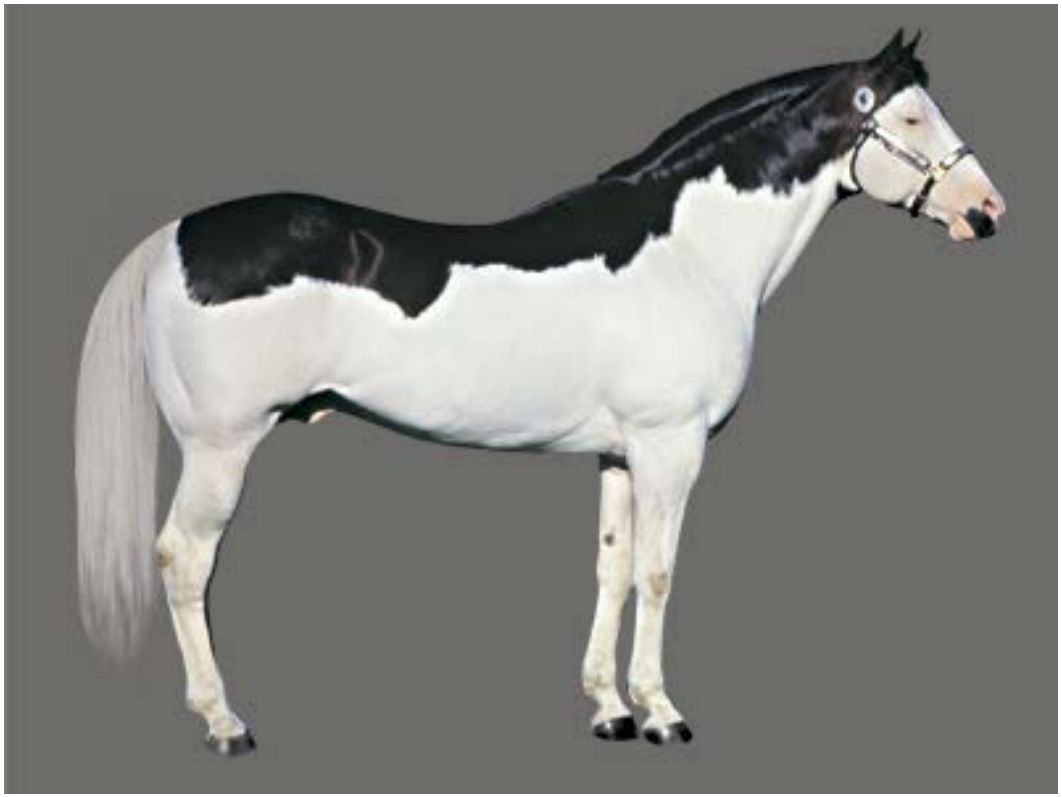

Photo courtesy of APHA

13. What kind of boots are pictured below?

A. Galloping boots
B. Skid boots
C. Brushing boots
D. Tendon boots

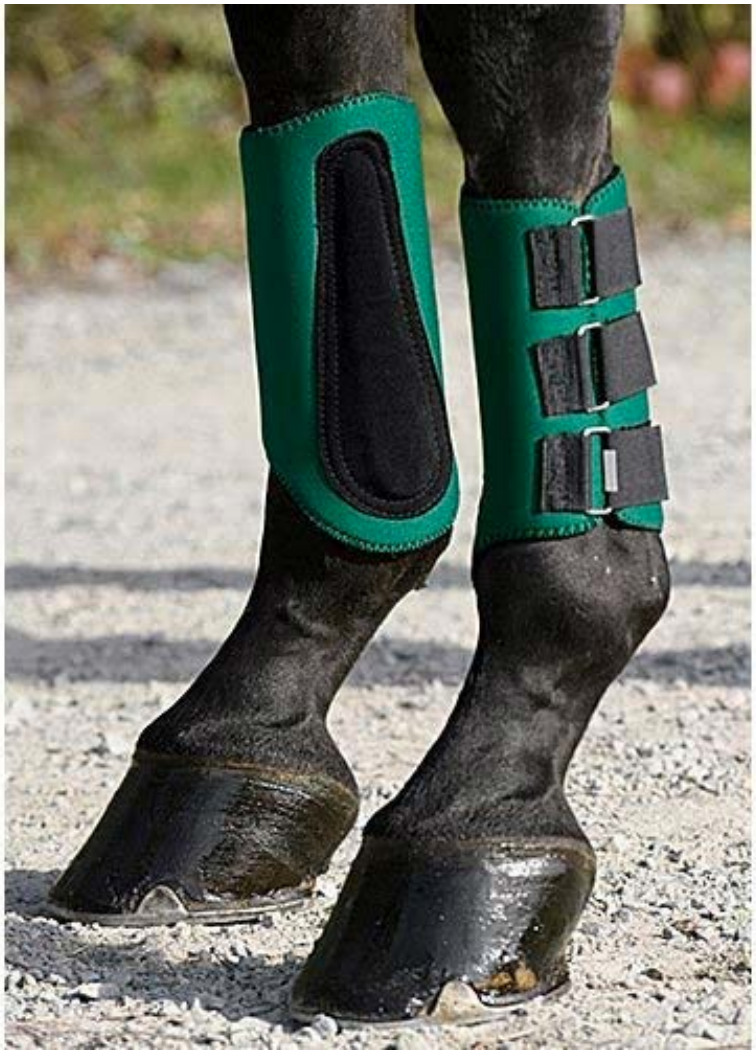

Photo courtesy of Dover Saddlery

14. What poison is produced by this insect?

A. Monensin
B. Cantharidin
C. Cyanide
D. Anthrax

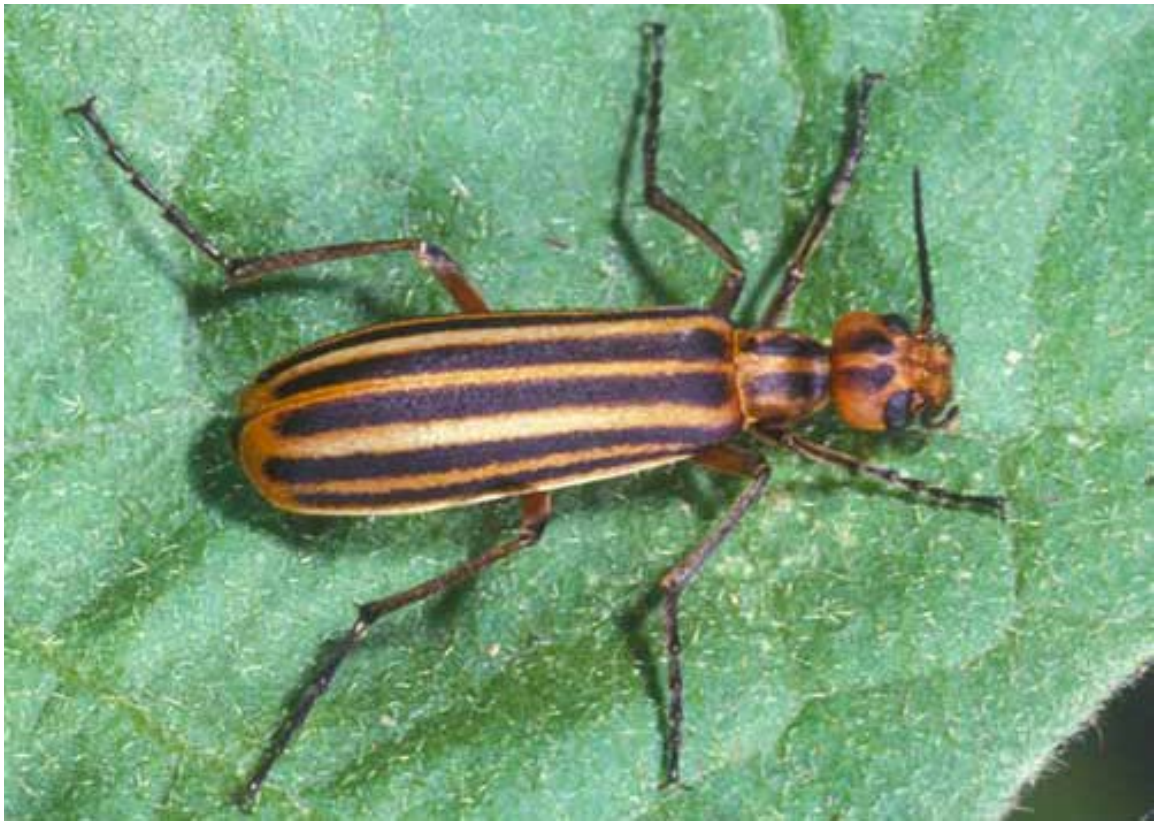

Photo courtesy of University of Florida

15. The crossing of these two horses may result in what genetic disorder?

A. Lethal white foal syndrome
B. Hyperkalemic periodic paralysis
C. Osteochondrosis
D. Rhabdomyolysis

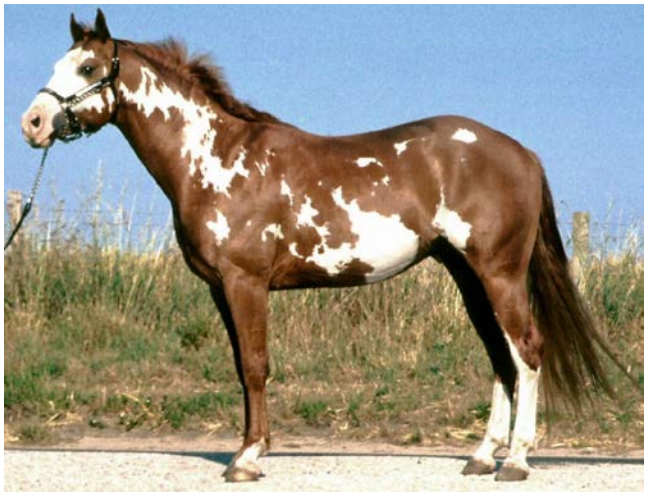

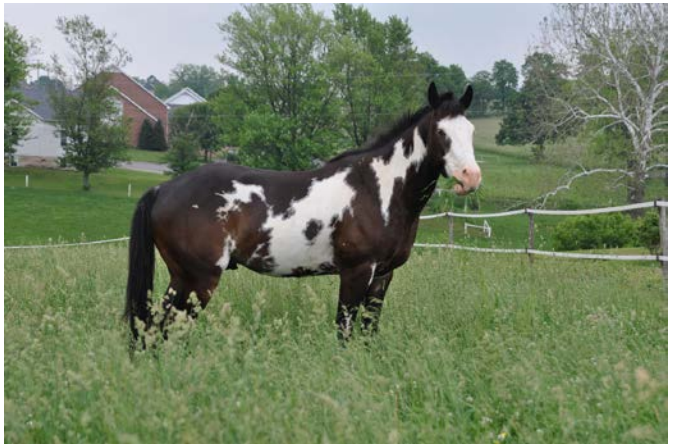

Photos courtesy of Wikimedia Commons

16. What is the rate of passage of the structure labeled “D?”

A. 15 minutes
B. 30 minutes
C. 2 hours
D. Immediate

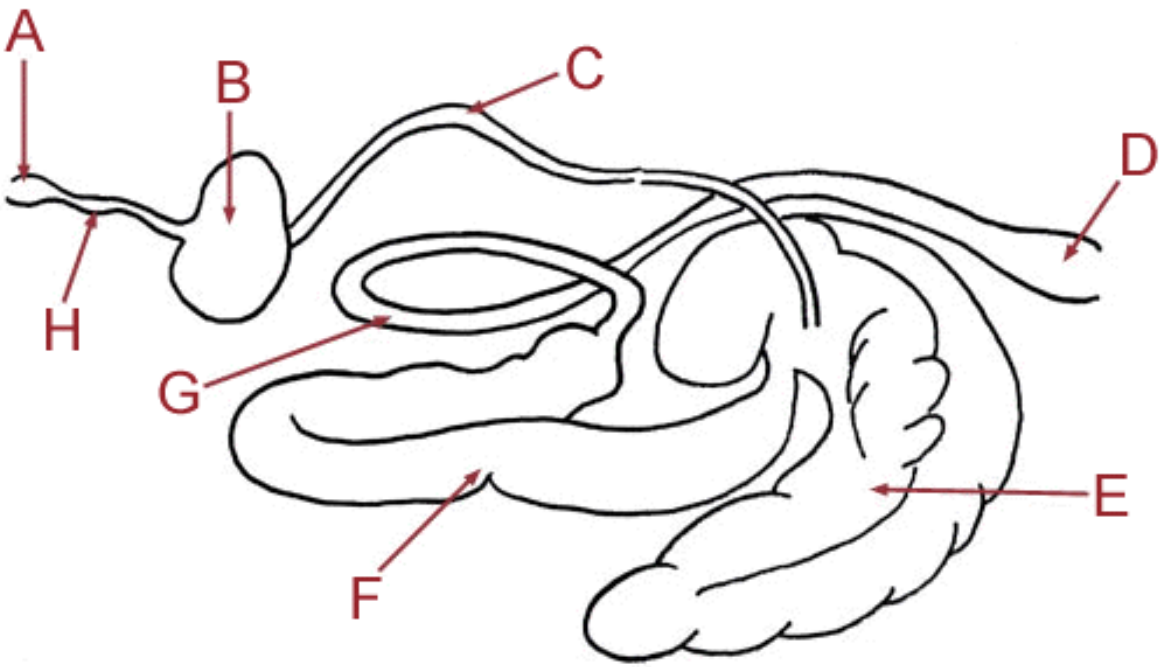

Photos courtesy of University of Kentucky

17.

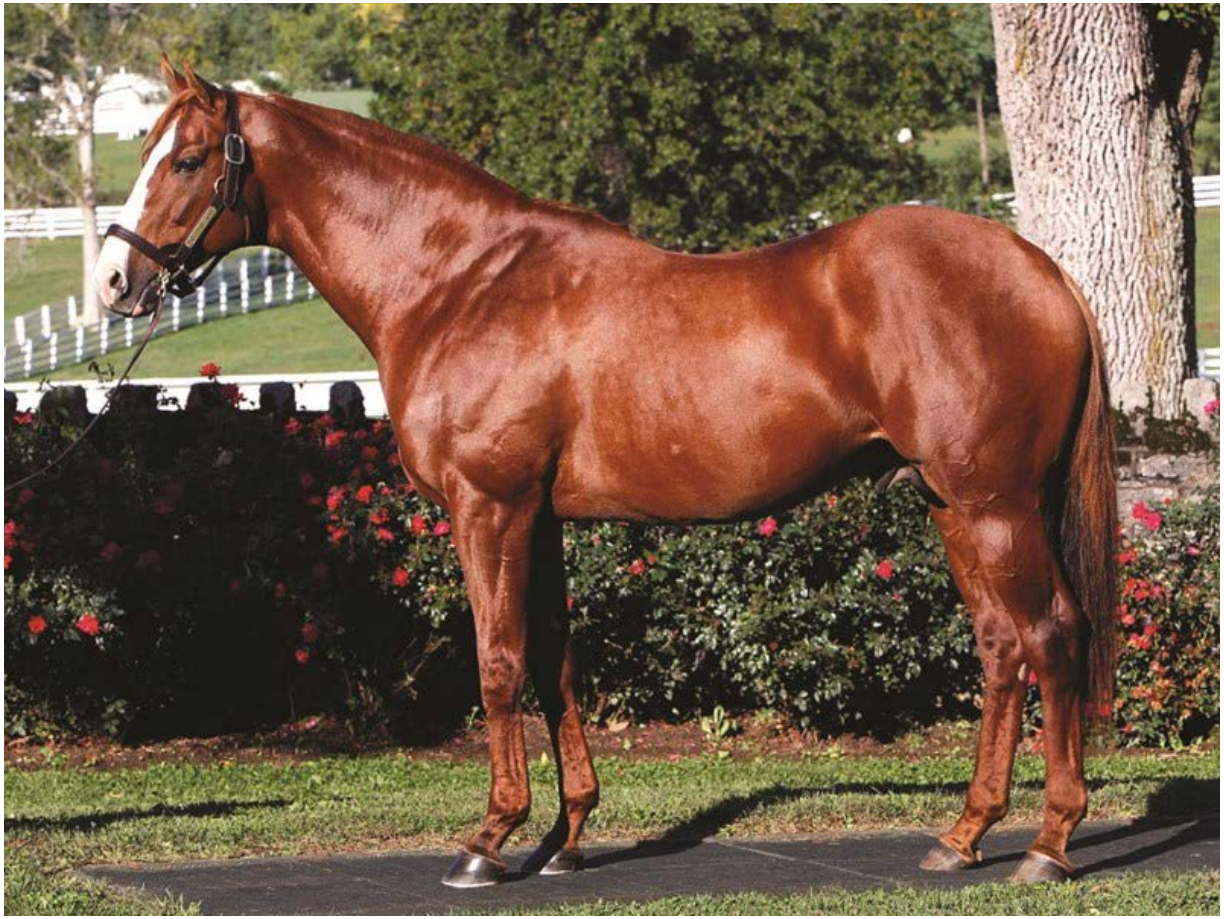

What color would a South American horseman consider this horse?

A. Ruano
B. Tostado
C. Alazan
D. Rosadero

Photo courtesy of Blood-Horse

18.

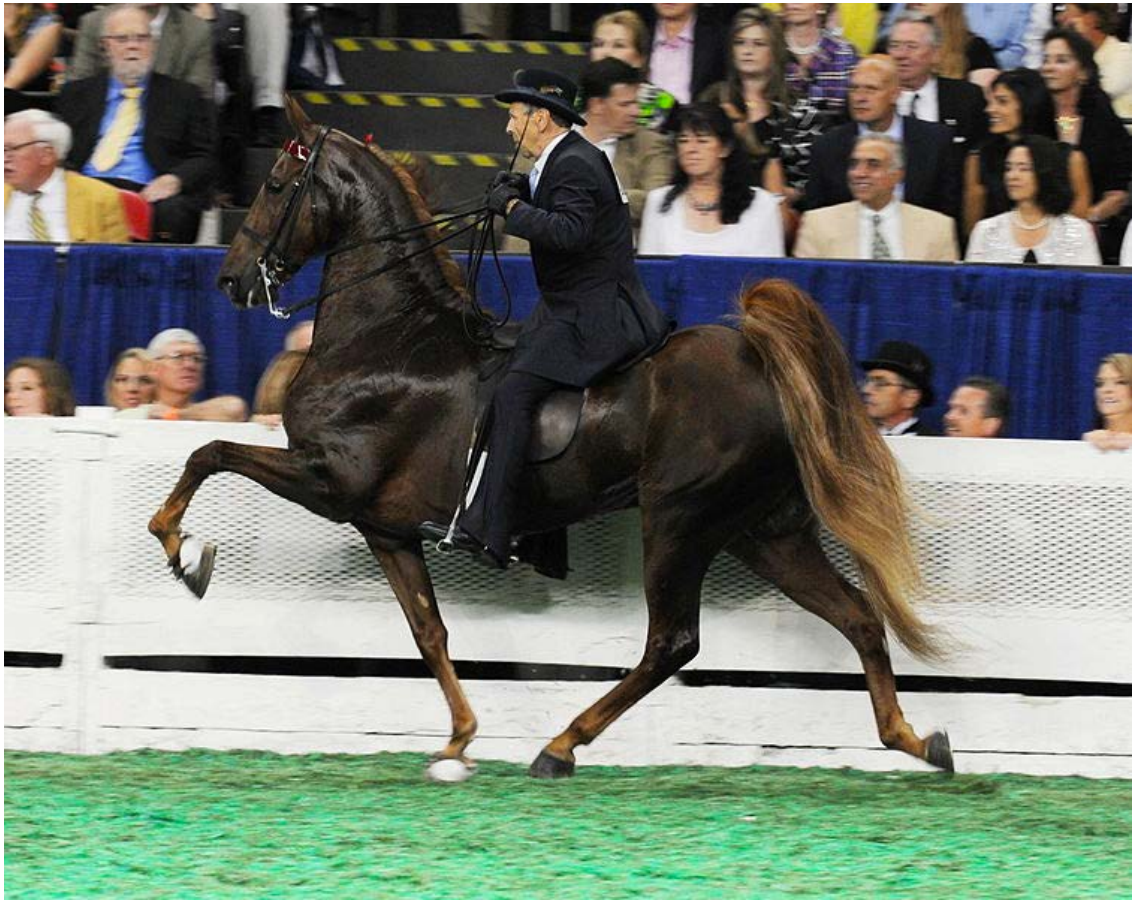

What four-beat, lateral gait is this horse performing?

A. Running walk
B. Slow gait
C. Amble
D. Rack

Photo courtesy of Wikimedia Commons

19.

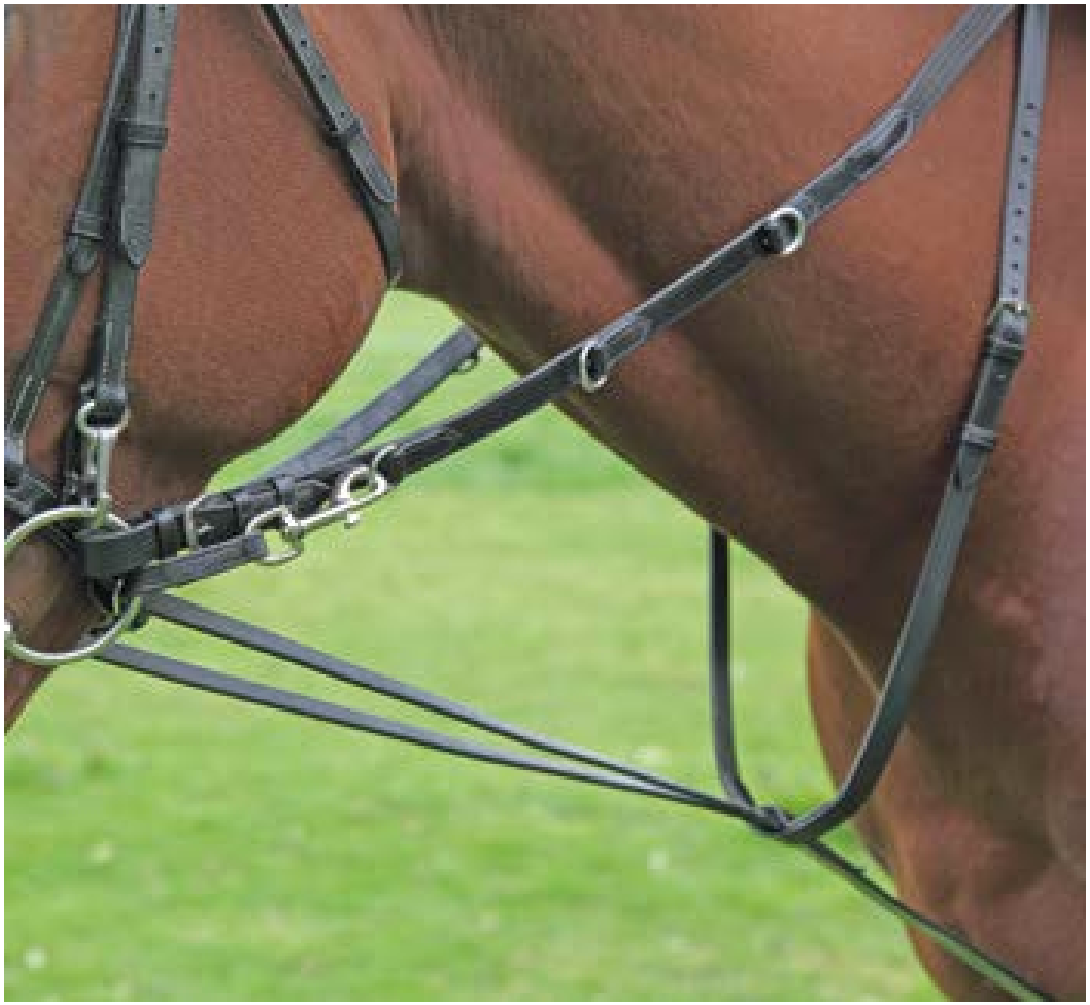

What piece of equipment is pictured?

A. Running martingale
B. Standing martingale
C. German martingale
D. Irish martingale

Photo courtesy of English Tack Shop

20.

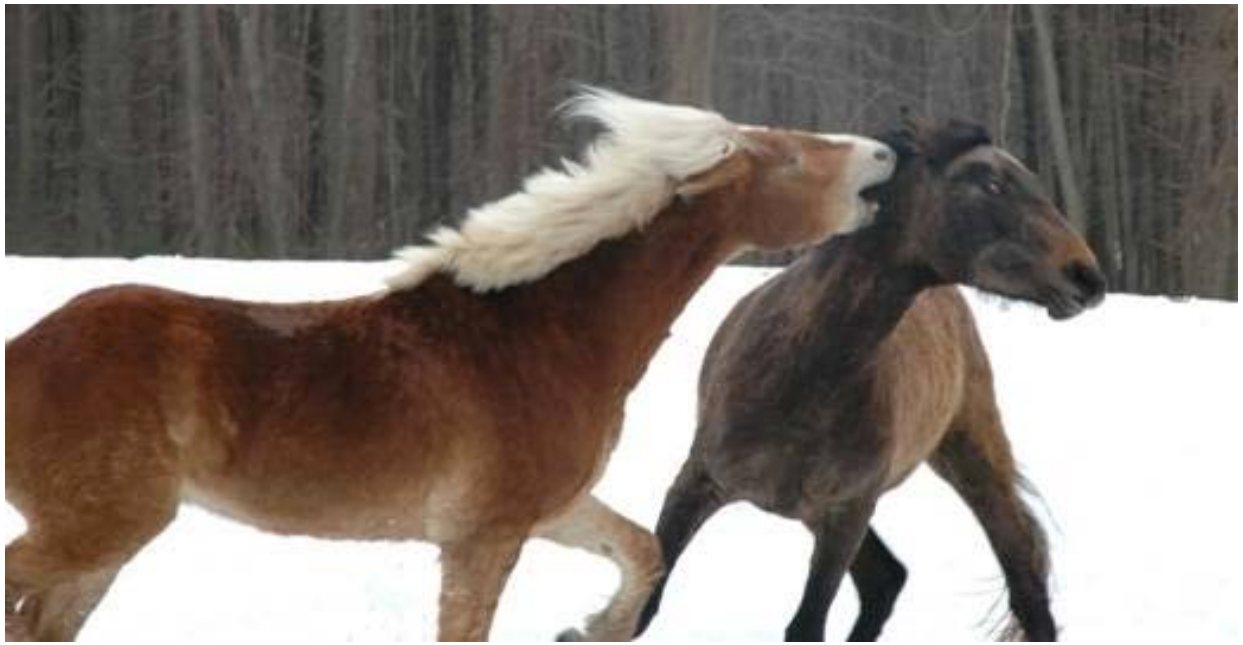

If a mare displays this behavior towards a stallion, what period of the estrous cycle is she most likely in?

A. Anestrus
B. Diestrus
C. Estrus
D. Metestrus

Photo courtesy of Horse Courses Online

21.

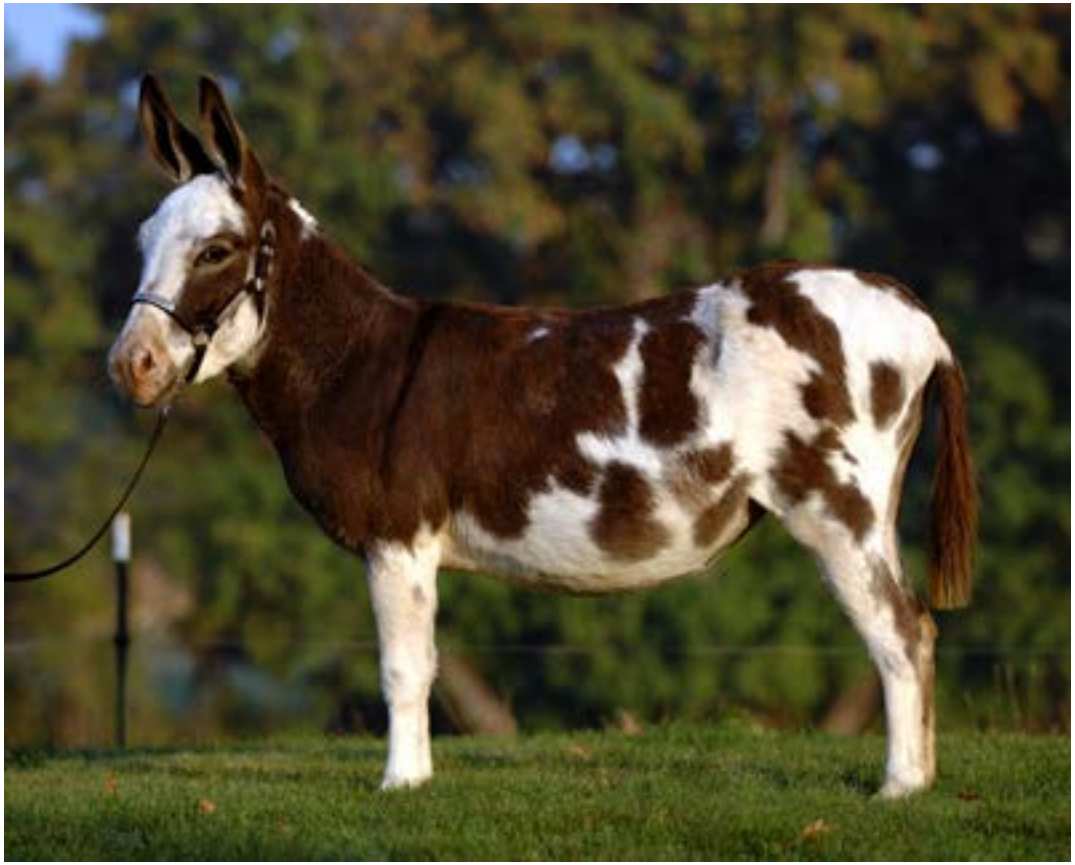

What registry would be the best fit for this equine?

A. American Council of Spotted Asses
B. American Mule Association
C. American Mustang and Burro Association
D. American Miniature Horse Association

Photo courtesy of Benson Ranch

22.

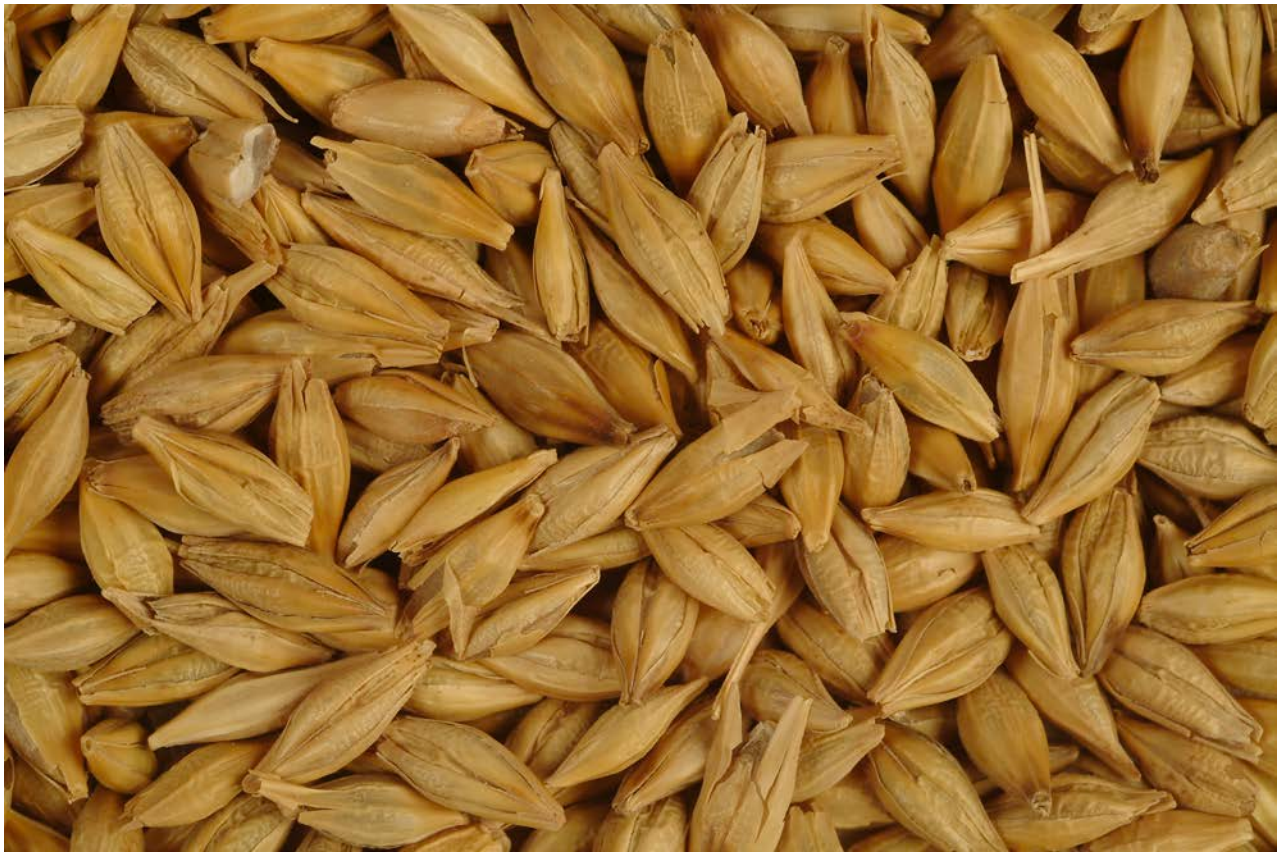

What grain is pictured below?

A. Sorghum
B. Rye
C. Wheat
D. Barley

Photo courtesy of Bellingham Tap Trail

23.

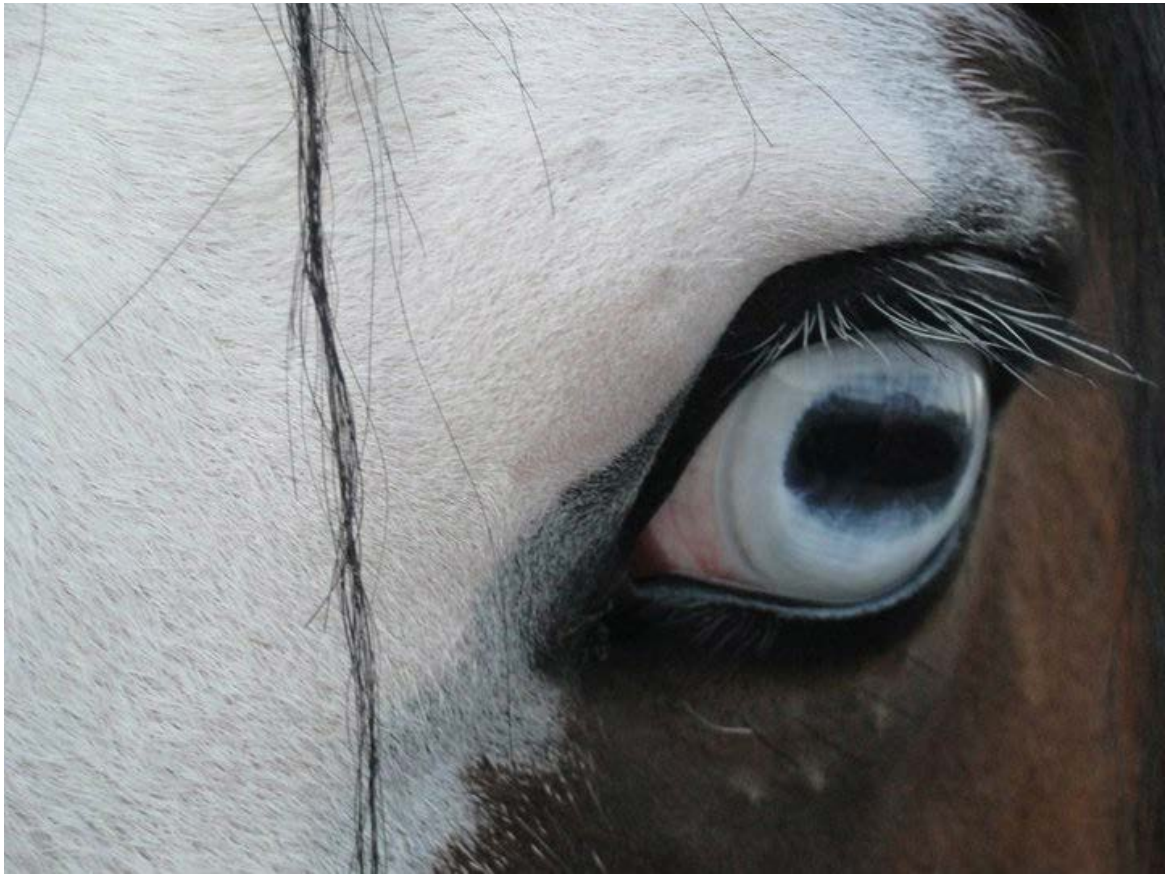

Which description does **not** match the eye pictured?

A. Wall eye
B. Haw eye
C. Crockery eye
D. China eye

Photo courtesy of Wikimedia Commons

24.

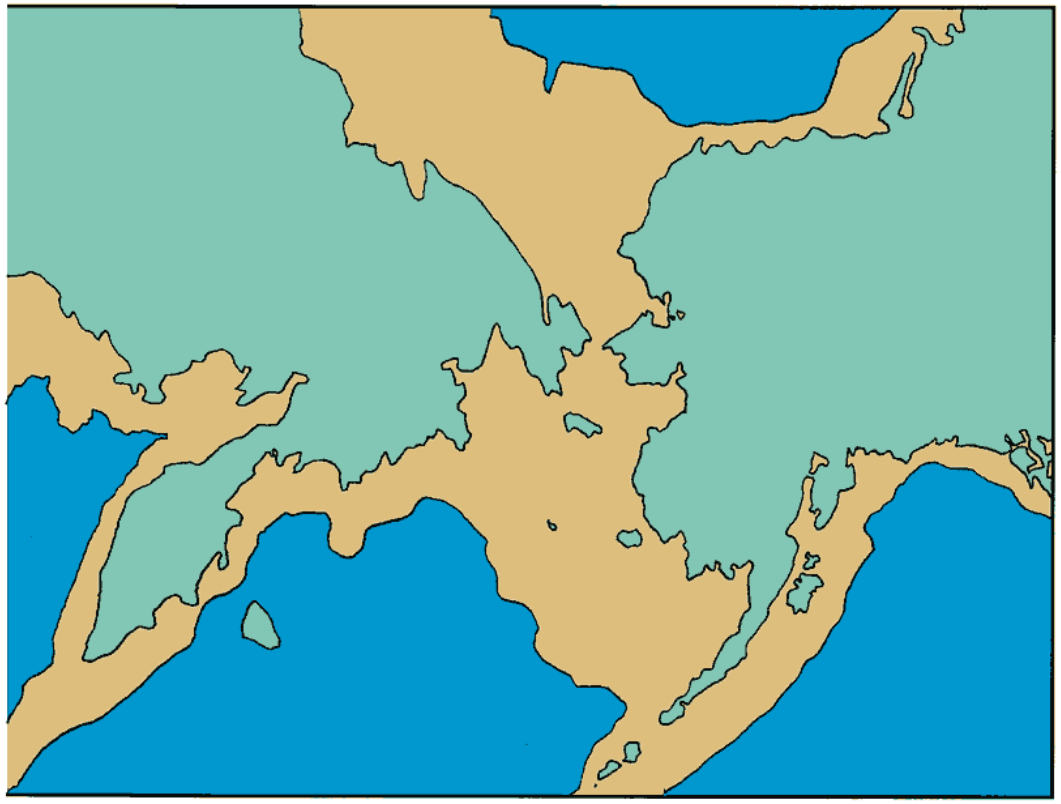

Scientists hypothesize that the horse migrated across a land bridge (in beige) that connected Alaska to what region?

A. Middle East
B. Mongolia
C. Siberia
D. Urals

Photo courtesy of Polar Field Services

25.

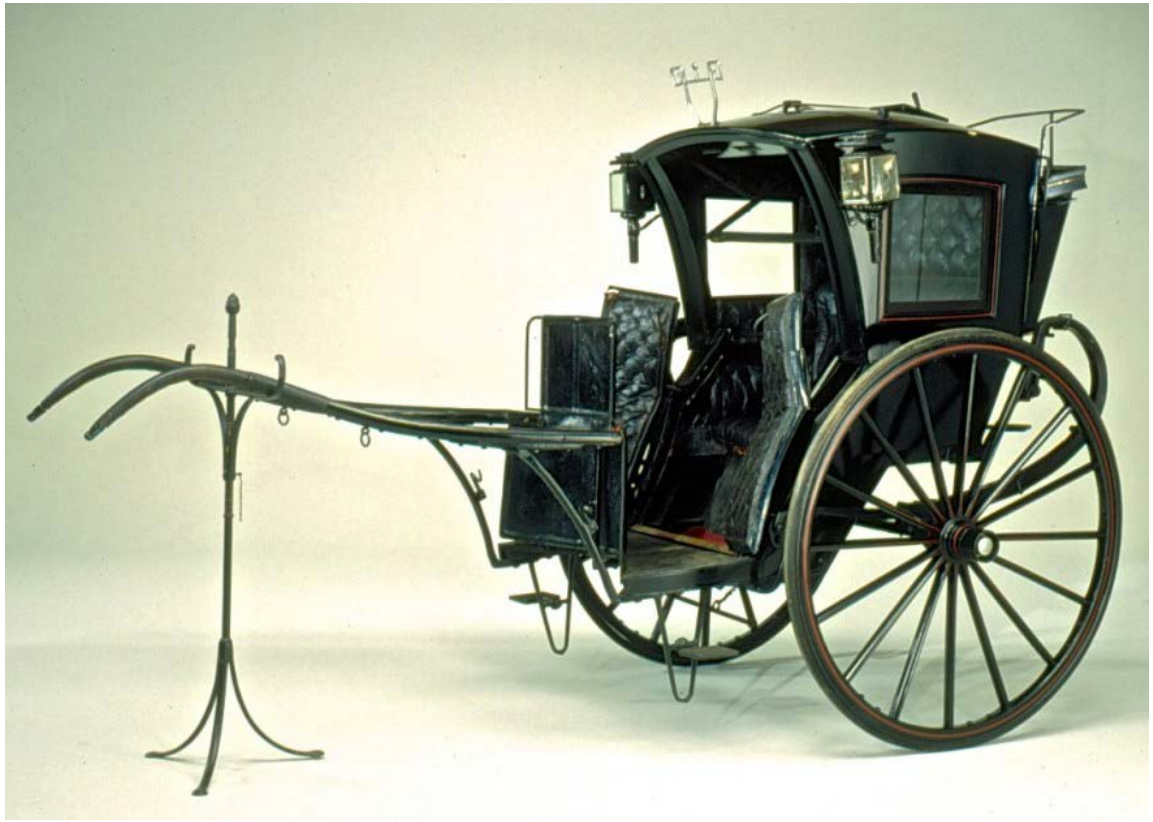

What type of carriage is pictured?

A. Stage coach
B. Berlin
C. D'orsay
D. Hansom cab

Photo courtesy of The Long Island Museum of American Art, History, and Carriages

26.

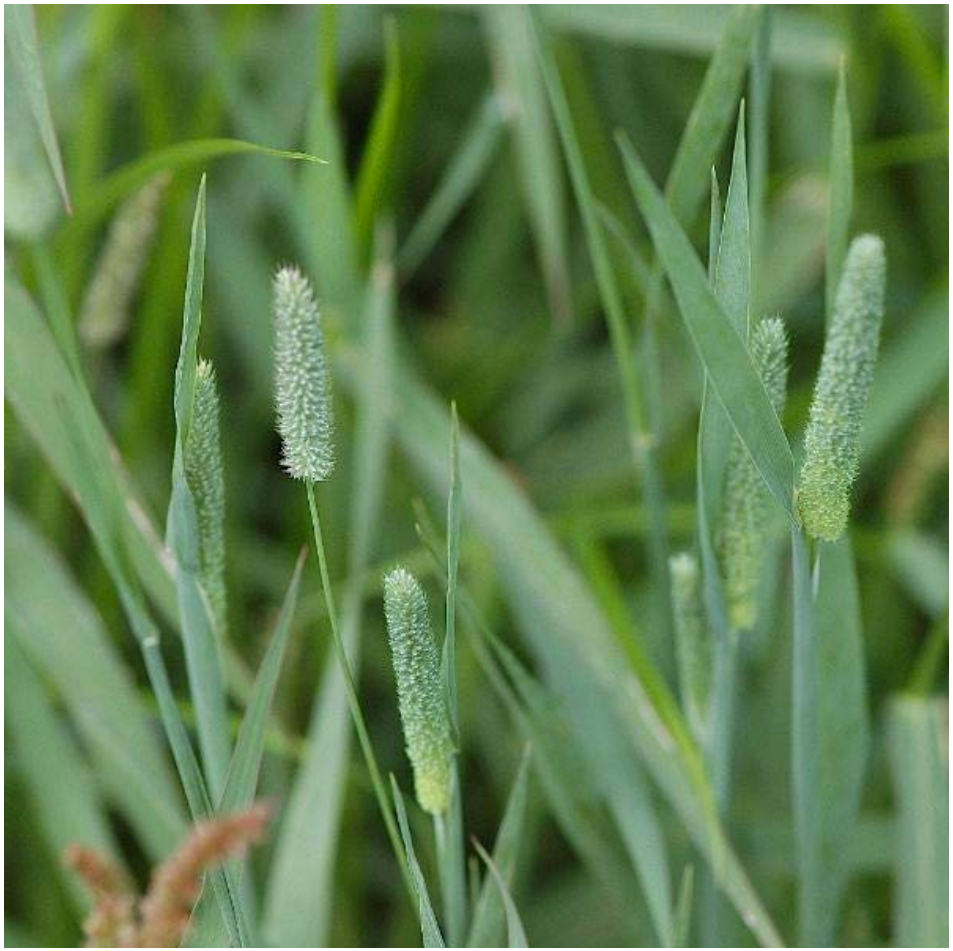

Which forage is pictured below?

A. Kentucky bluegrass
B. Timothy
C. Orchard grass
D. Tall fescue

Photo courtesy of Seed World USA

27.

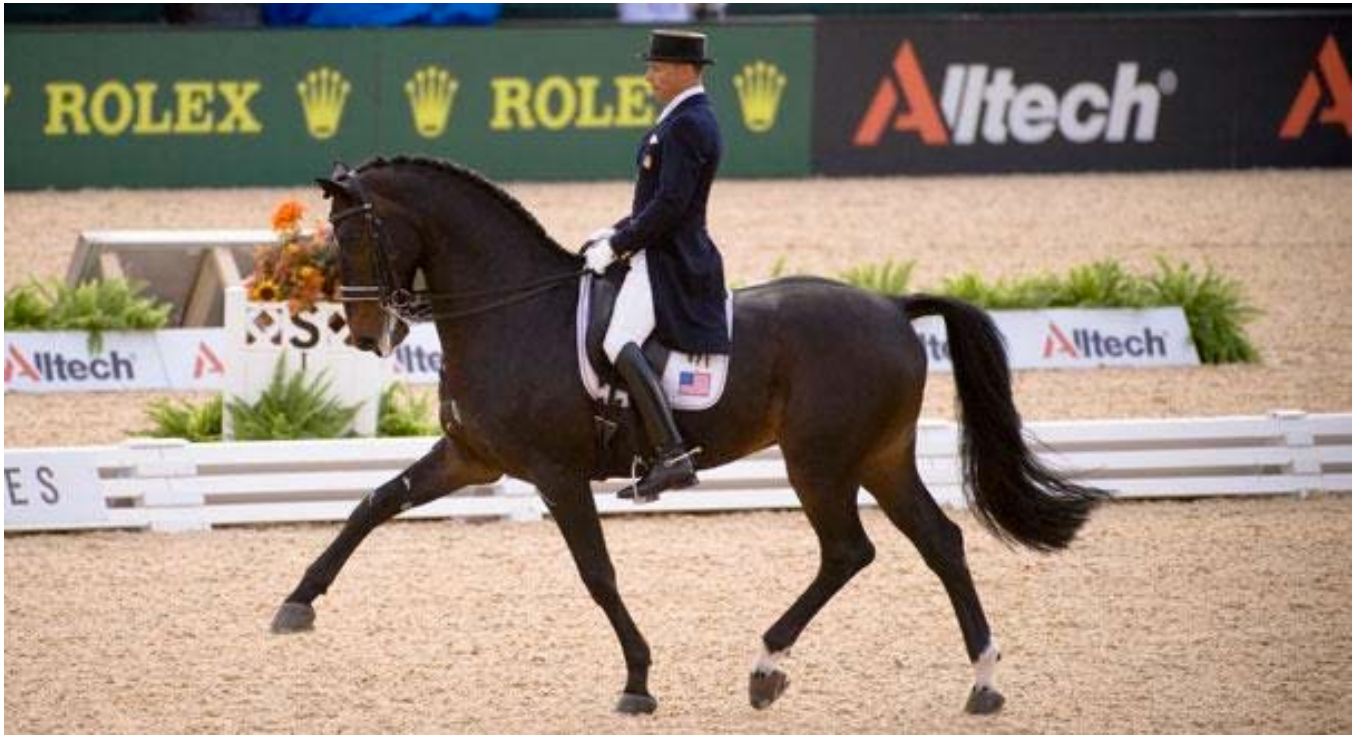

Which is not a term associated with the event pictured?

A. Volte
B. Ballatade
C. Pirouette
D. Piaffe

Photo courtesy of Politico

28.

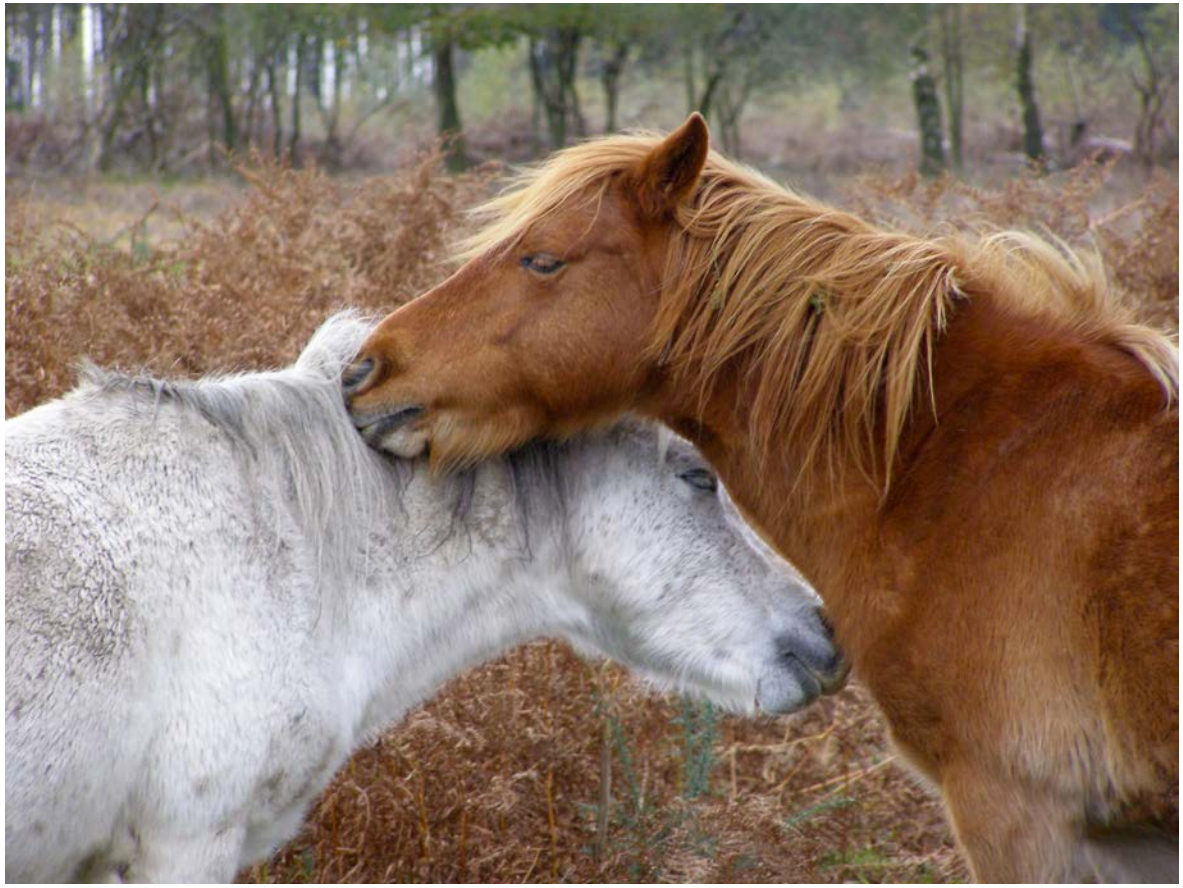

What behavior is pictured?

A. Contactual
B. Et-Epimeletic
C. Agnostic
D. Investigative

Photo courtesy of Equinox Horse

29. What defect does the hoof labeled “2” have?

A. Corns
B. Contracted heels
C. Founder
D. There is no defect pictured

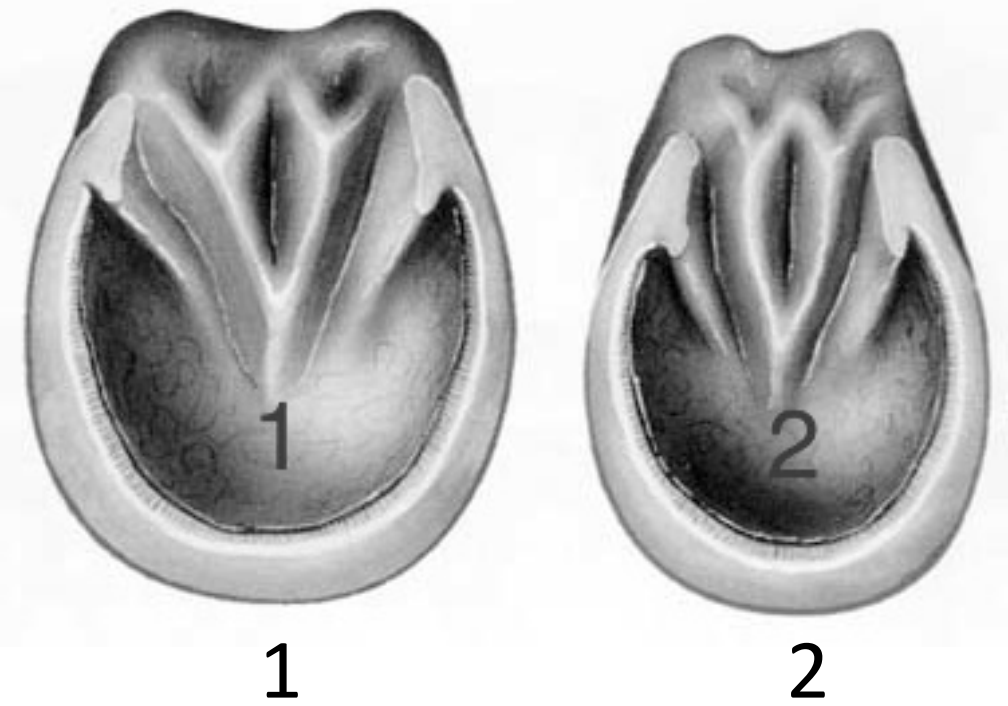

Photo courtesy of California Thoroughbred Breeders Association

30. What gene controlled the coloring of this horse's points?

A. A
B. D
C. E
D. RN

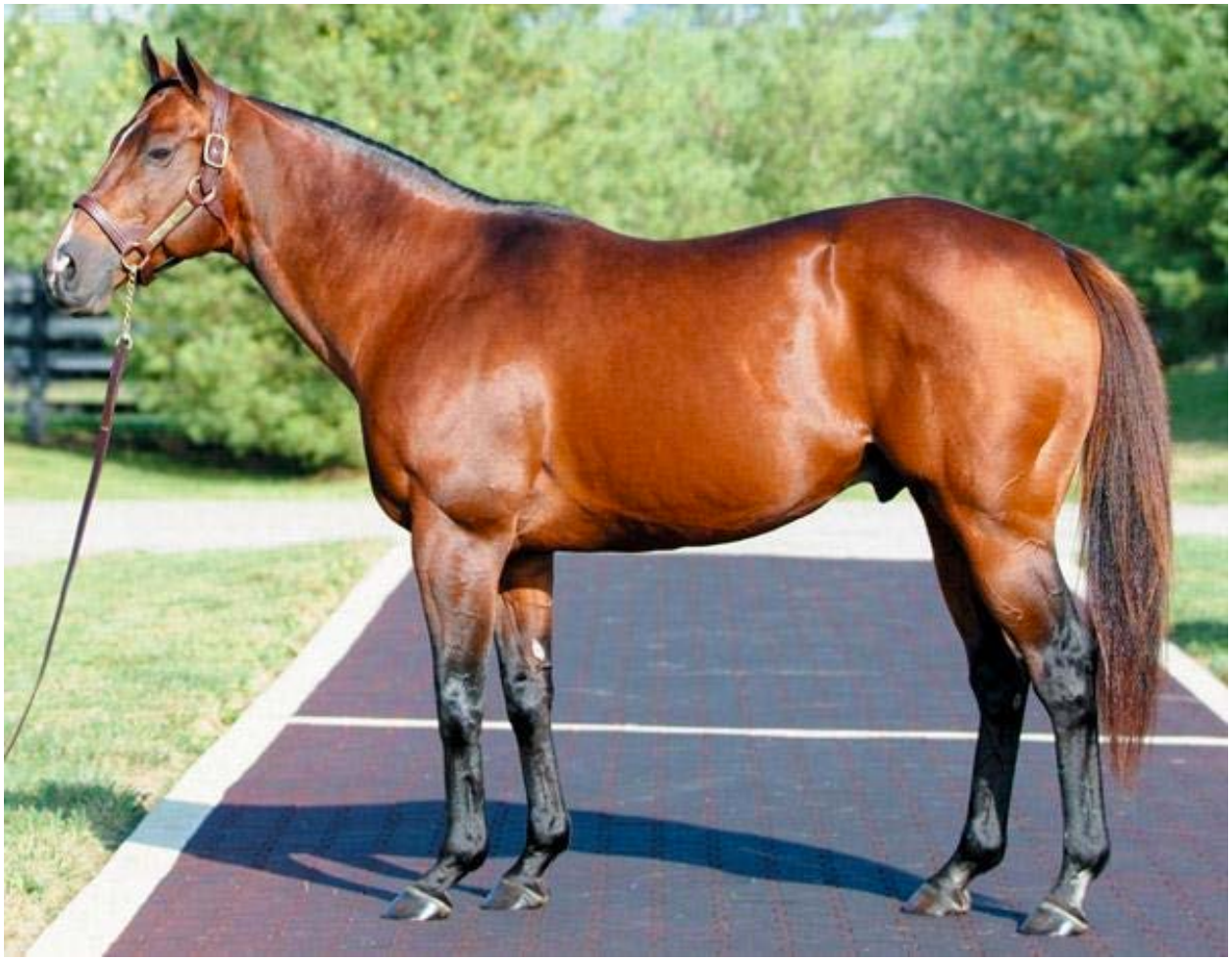

Photo courtesy of Taylor Made Stallions

31. Approximately how fast is this horse moving?

A. 8 mph
B. 12 mph
C. 20 mph
D. 30 mph

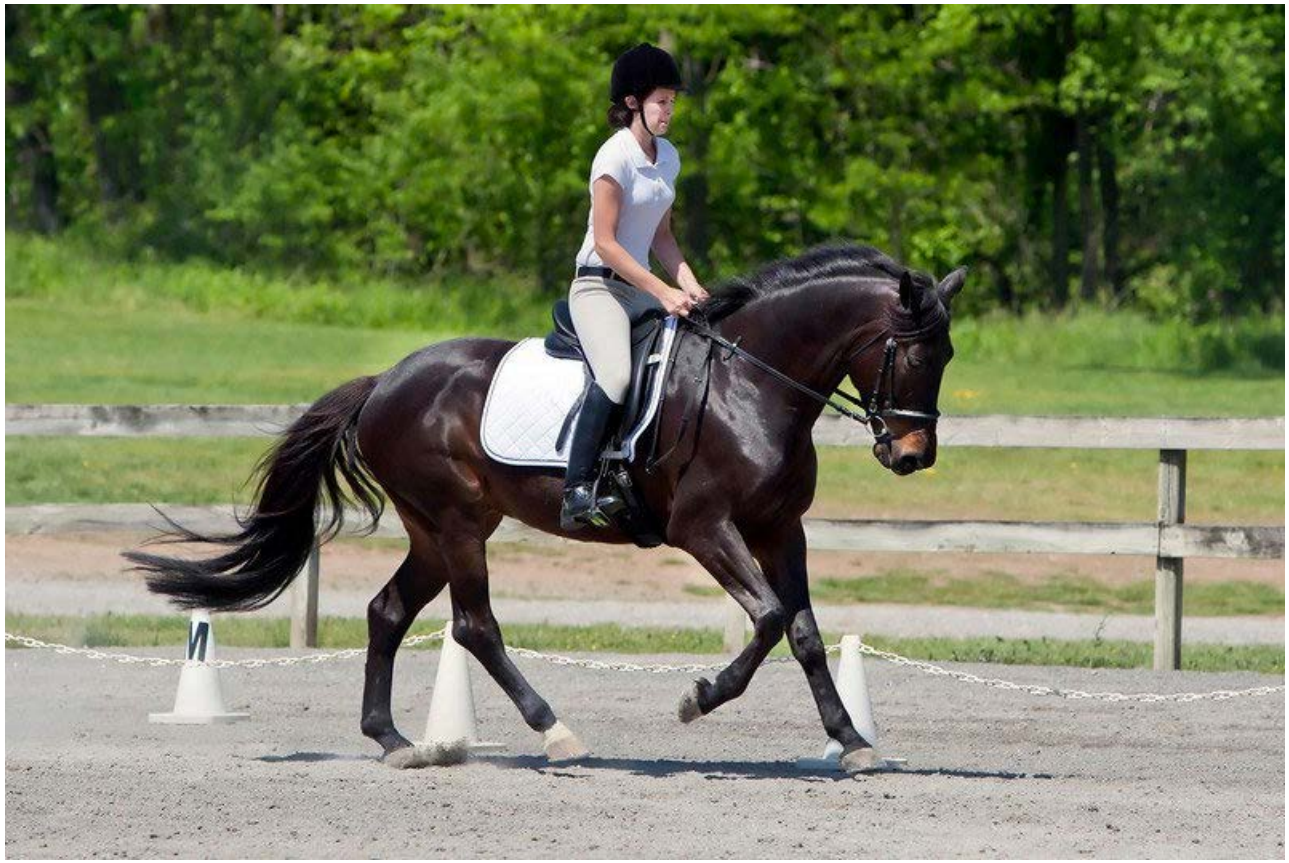

Photo courtesy of RiverBend Stables

32. What muscle is the arrow pointing to?

A. Femoral biceps
B. Latissimus dorsi
C. Gastrocnemius
D. Deltoid

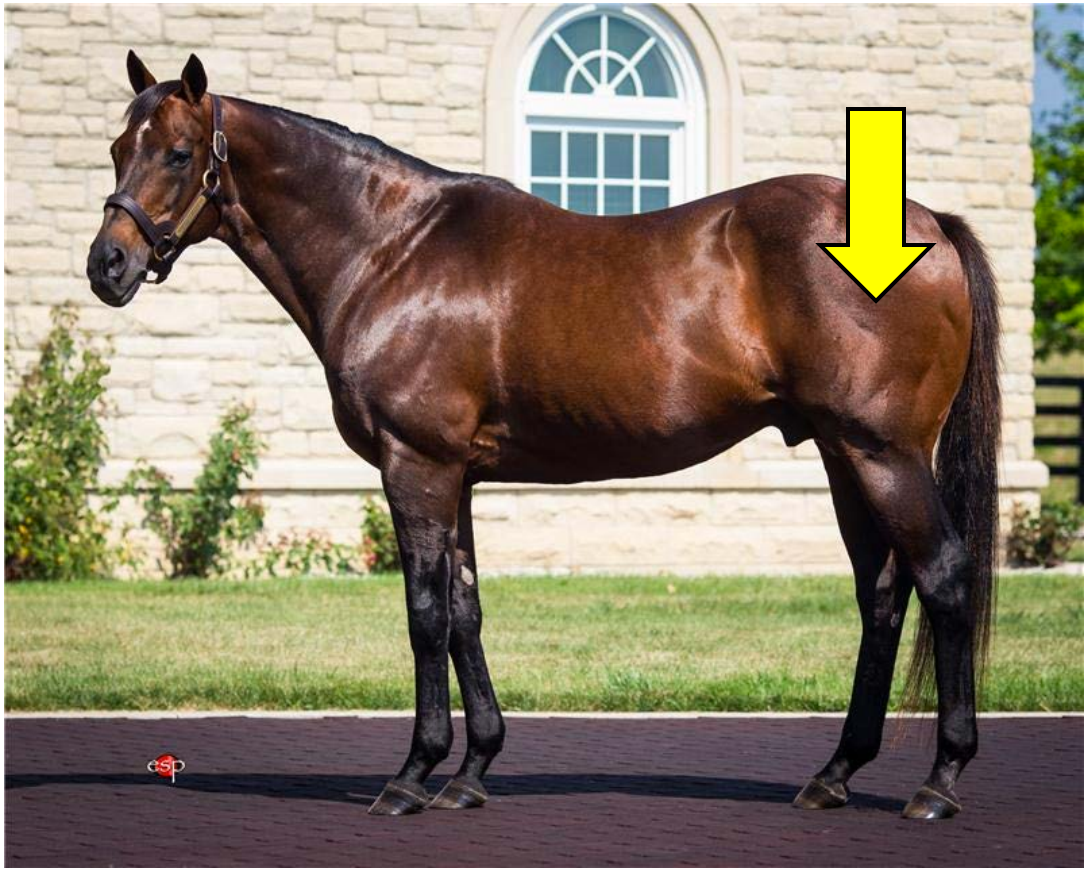

Photo courtesy of Adena Springs

33. What poisonous plant is pictured?

A. Larkspur
B. Foxglove
C. Monkshood
D. Buttercup

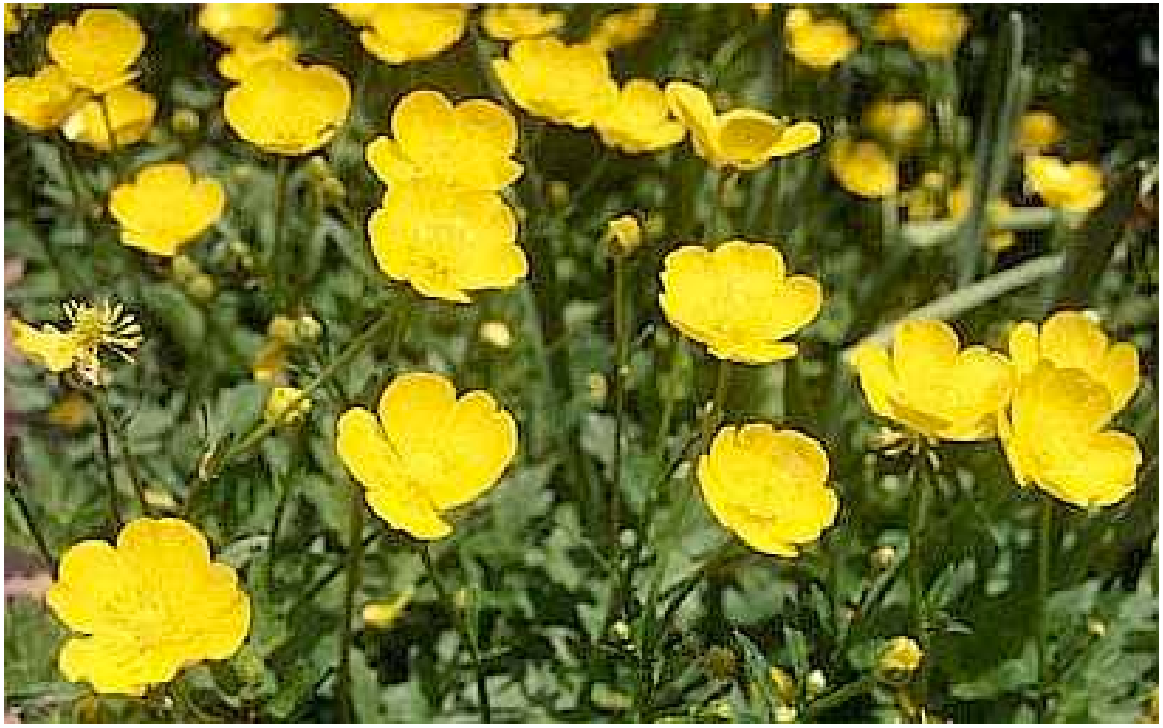

Photo courtesy of Colorado State University

34. What event is pictured?

A. Pleasure driving
B. Recreational driving
C. Marathon
D. Endurance driving

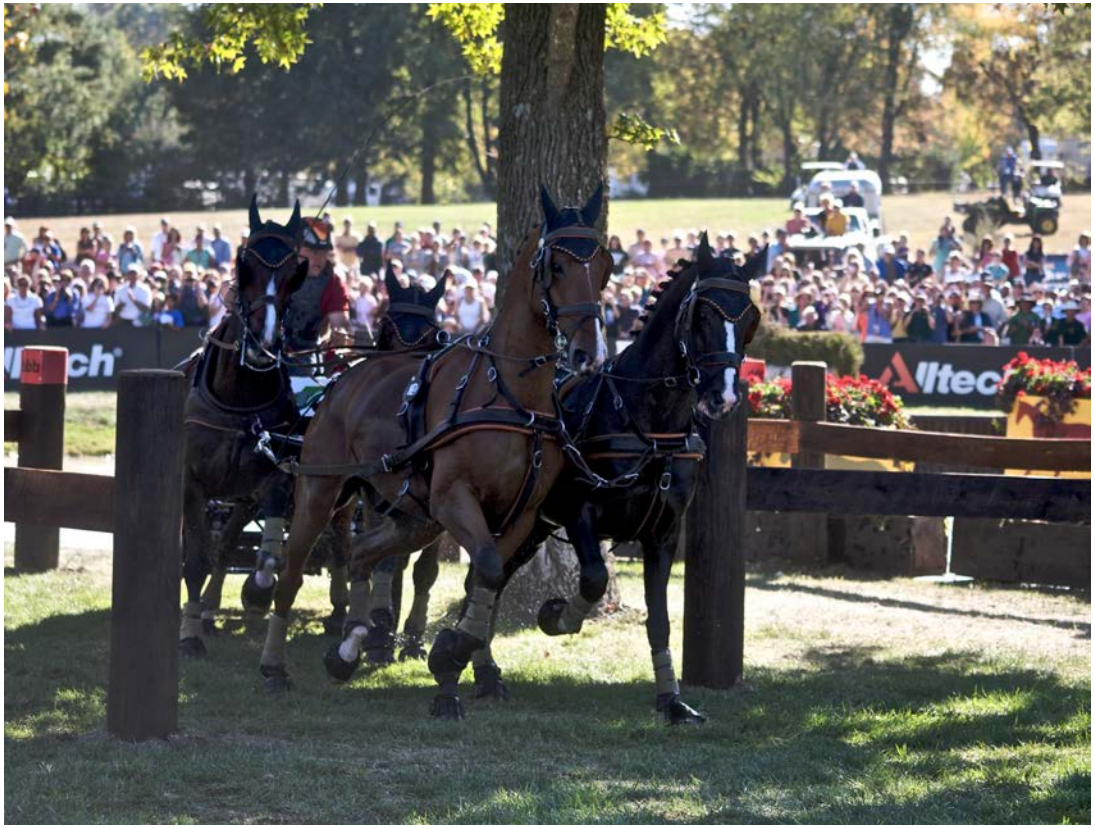

Photo courtesy of Wikimedia Commons

35.

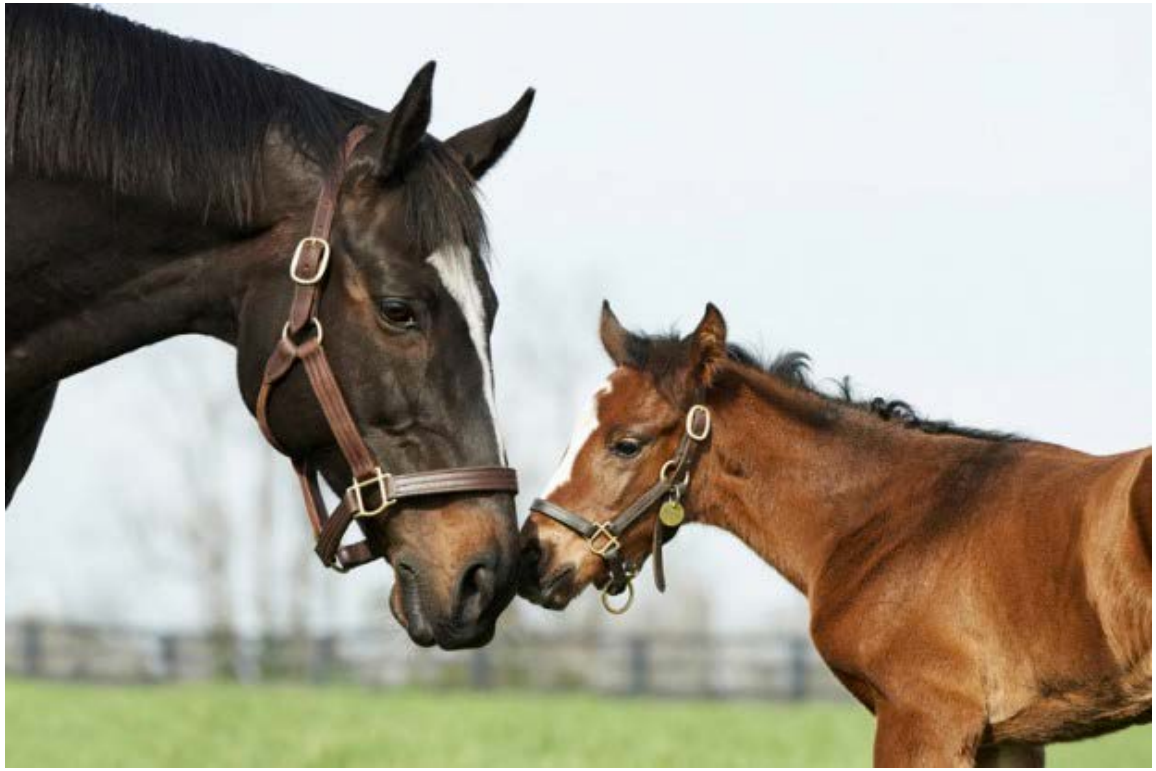

This mare had a foal 1 month ago and is now lactating. What percentage of her diet should be protein?

A. 8%
B. 10%
C. 13%
D. 16%

Photo courtesy of Zenyatta.com

36.

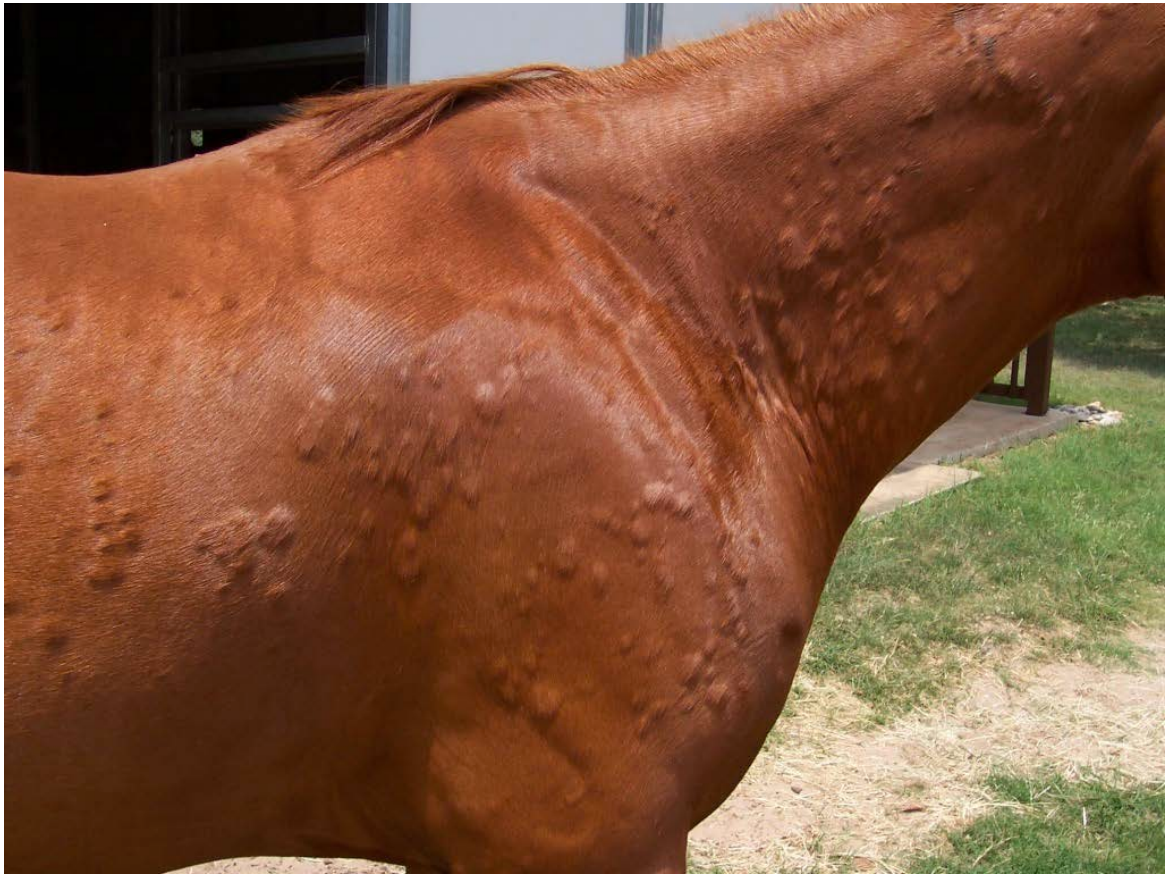

What is the scientific name for this condition?

A. Tricophytosis
B. Urticaria
C. Thumps
D. Sarcoma

Photo courtesy of Ride Magazine

37.

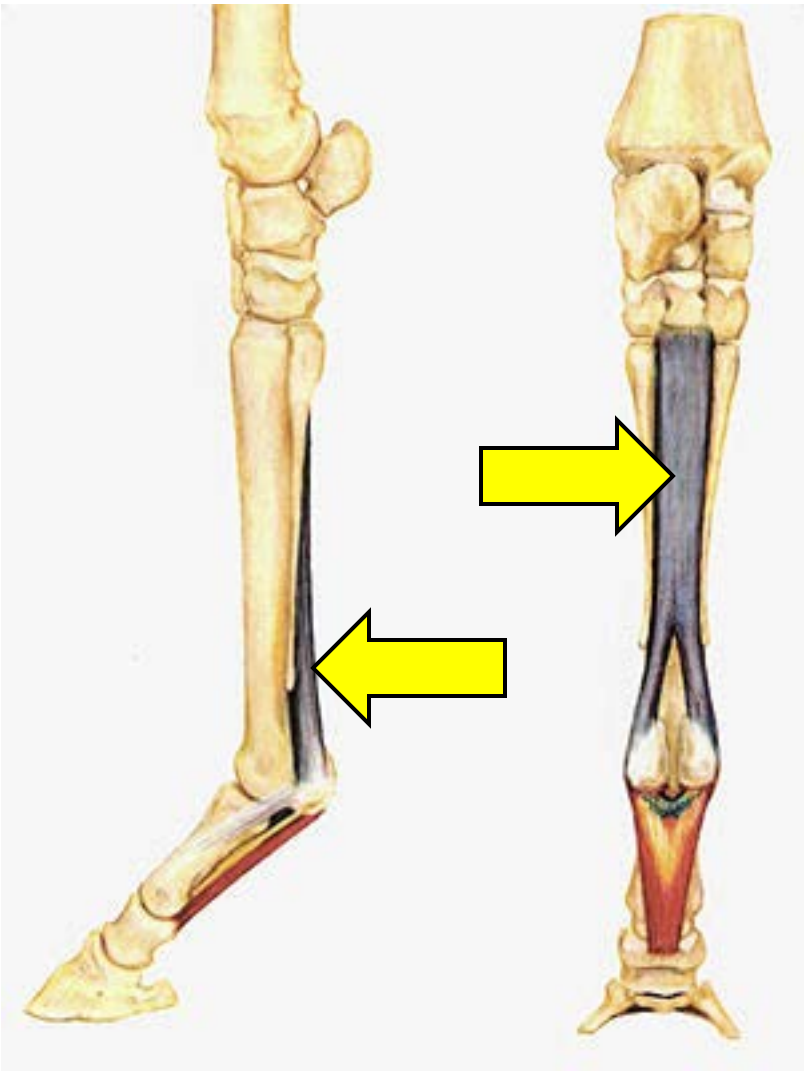

What structure is the arrow pointing to?

A. Suspensory ligament
B. Plantar ligament
C. Deep digital flexor tendon
D. Common digital extensor tendon

Photo courtesy of Foxvangen Farm

38.

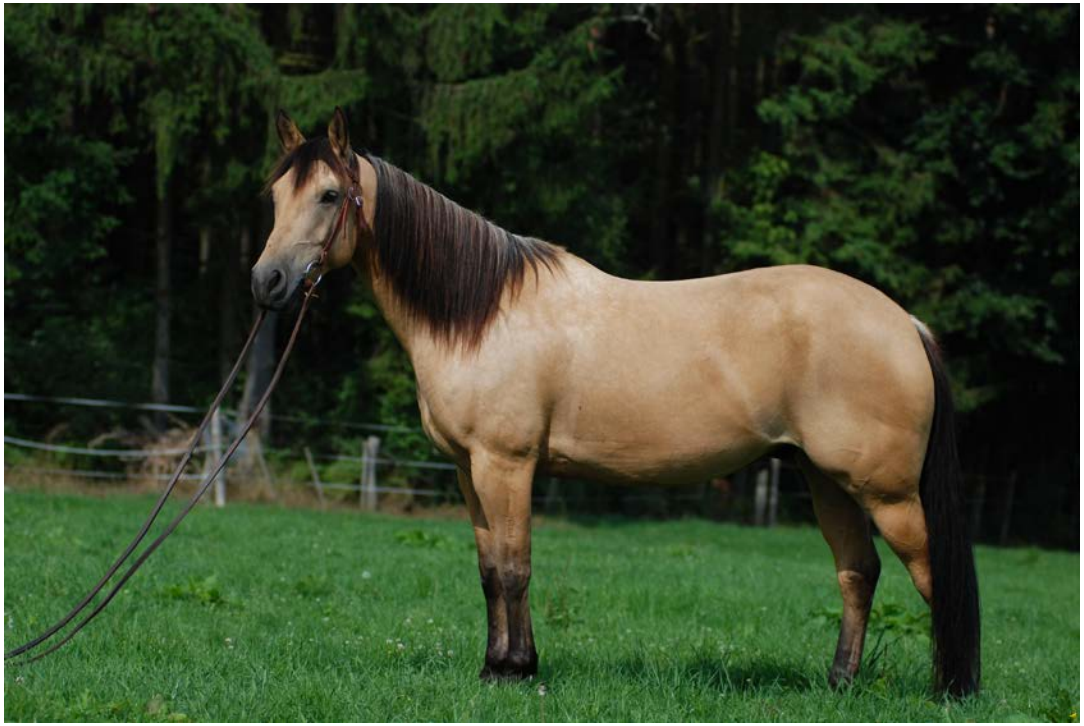

This color is the result of what?

A. Single dilution of chestnut
B. Double dilution of black
C. Double dilution of bay
D. Single dilution of bay

Photo courtesy of Wikimedia Commons

39.

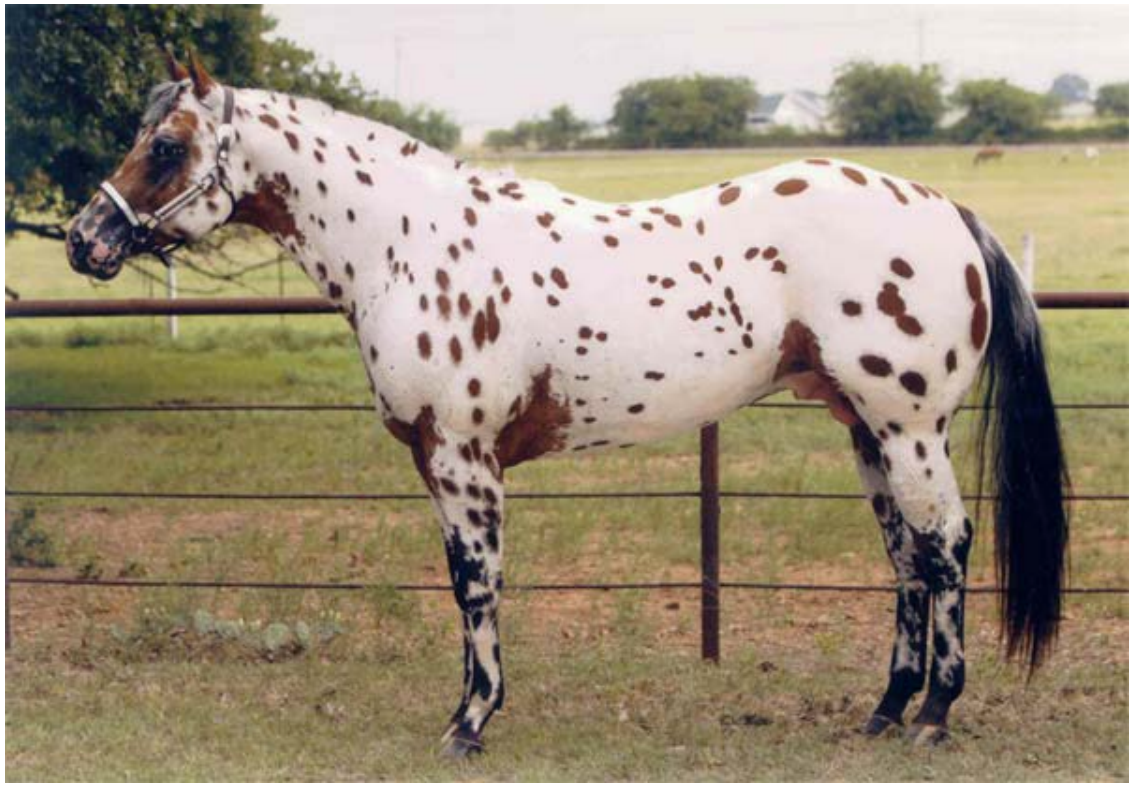

What was the original name for this breed of horse?

A. Perce Horse
B. Native Horse
C. Palouse Horse
D. Spotted Horse

Photo courtesy of Top Step Farm

40.

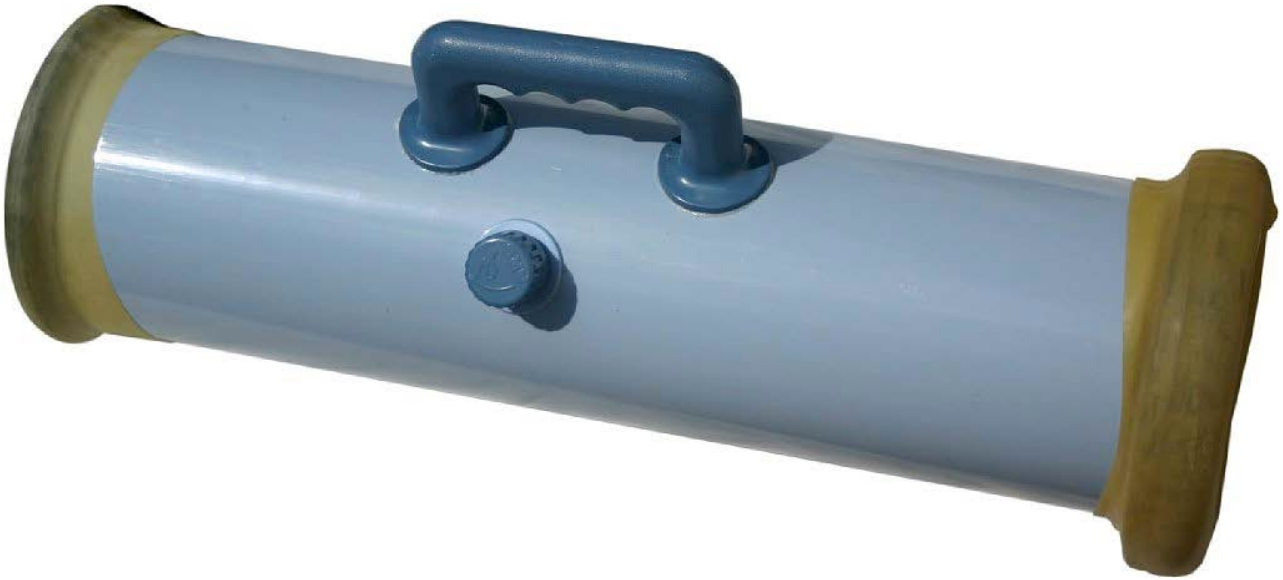

What model artificial vagina is pictured?

A. Colorado
B. Fujihara
C. Nebraska
D. Missouri

Photo courtesy of Minitube International

41.

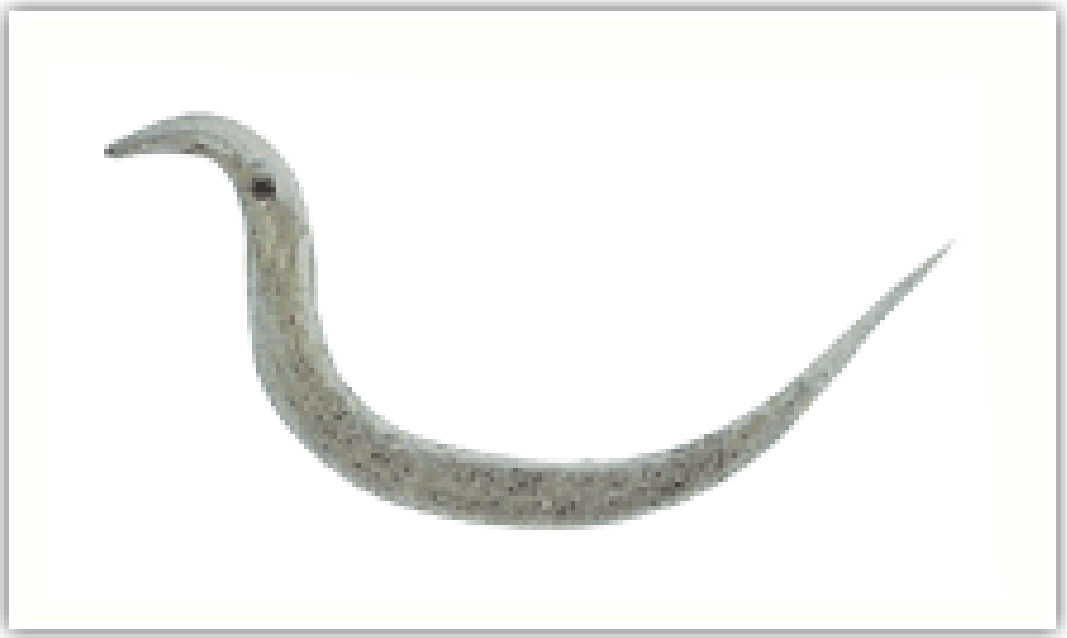

What parasite is pictured?

A. Strongyles
B. Strongyloides
C. Ascarids
D. Parascaris equorum

This photo appears courtesy of Ohio State University

Photo courtesy of Ohio State University

42.

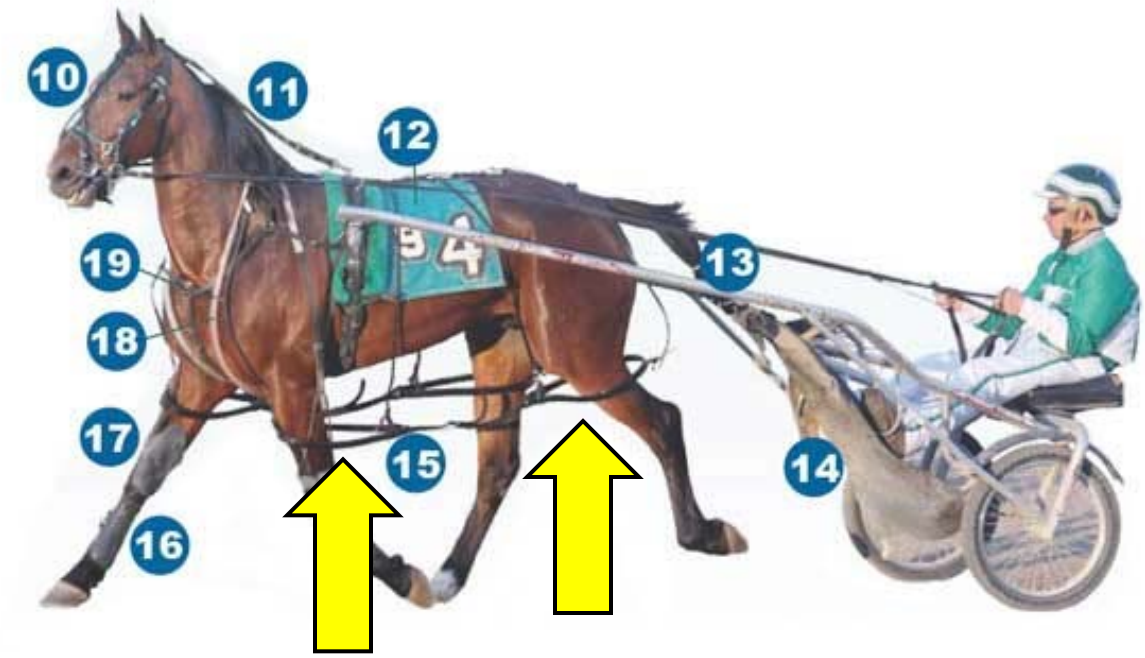

What is the slang term for the piece of tack labeled “15” and marked by arrows?

A. Indiana pants
B. Gullet rolls
C. Figure eight hobbles
D. Racing boots

Photo courtesy of Scarborough Downs

43.

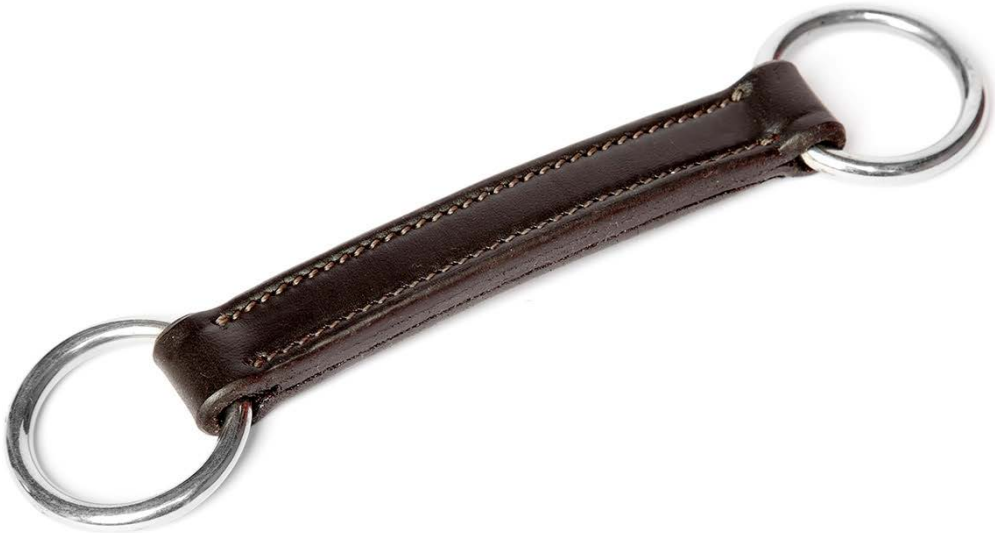

What piece of equipment is pictured?

A. Bib
B. Bit guard
C. Chifney bit
D. Irish martingale

Photo courtesy of English Bridles

44.

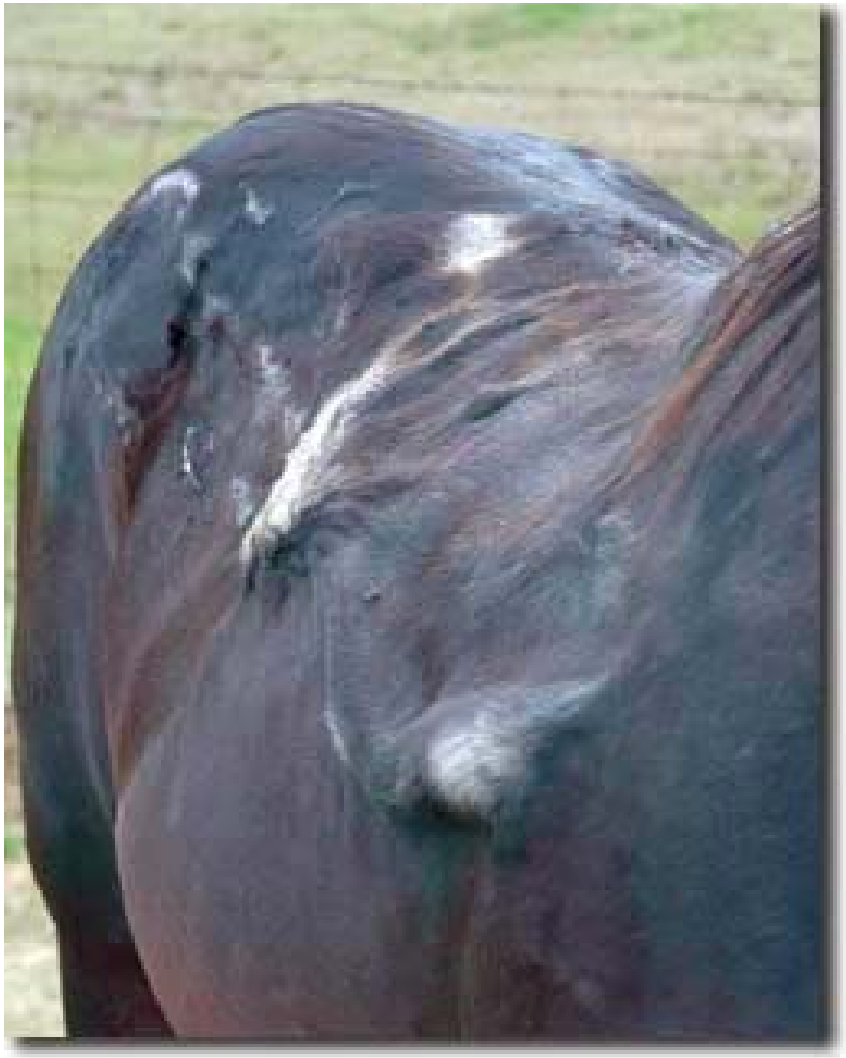

This horse is suffering from what condition?

A. Equine protozoal myeloencephalitis
B. Neonatal isoerythrolysis
C. Hereditary equine regional dermal asthenia
D. Cyanocobalamin

Photo courtesy of The Horse

45.

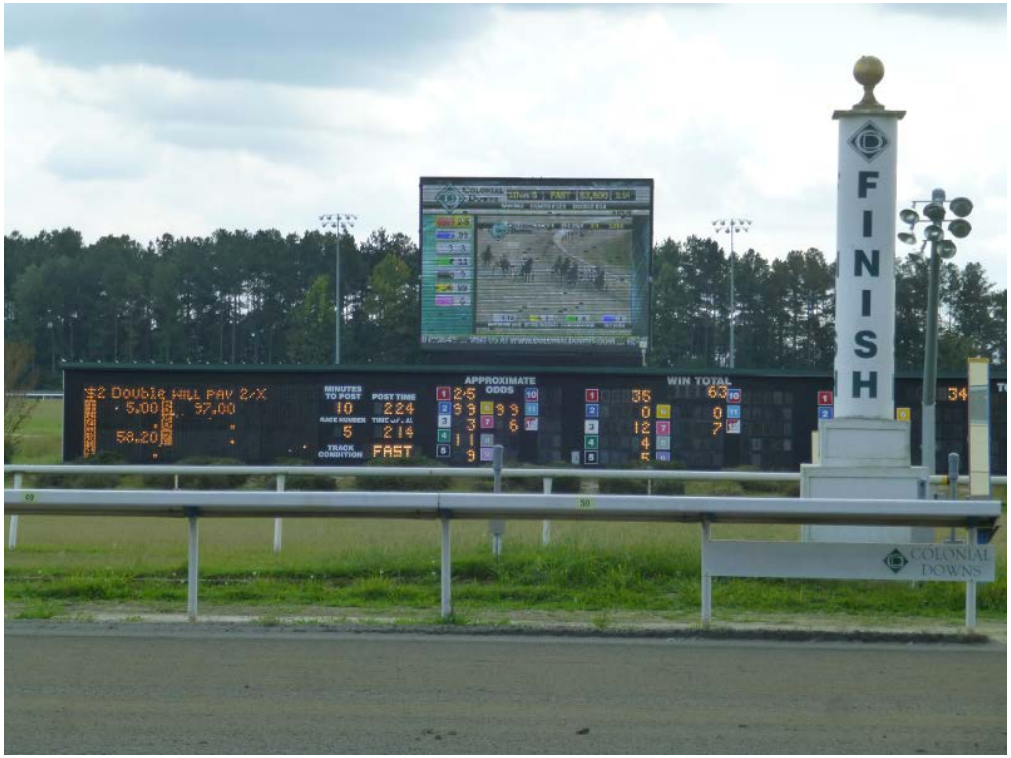

What is the large electronic display at a racetrack called?

A. Scoreboard
B. Jumbotron
C. Tote board
D. Handicap board

Photo courtesy of Virginia Places

46. What bone is the arrow pointing to?

A. Distal sesamoid
B. Long pastern
C. Coffin bone
D. Proximal sesamoid

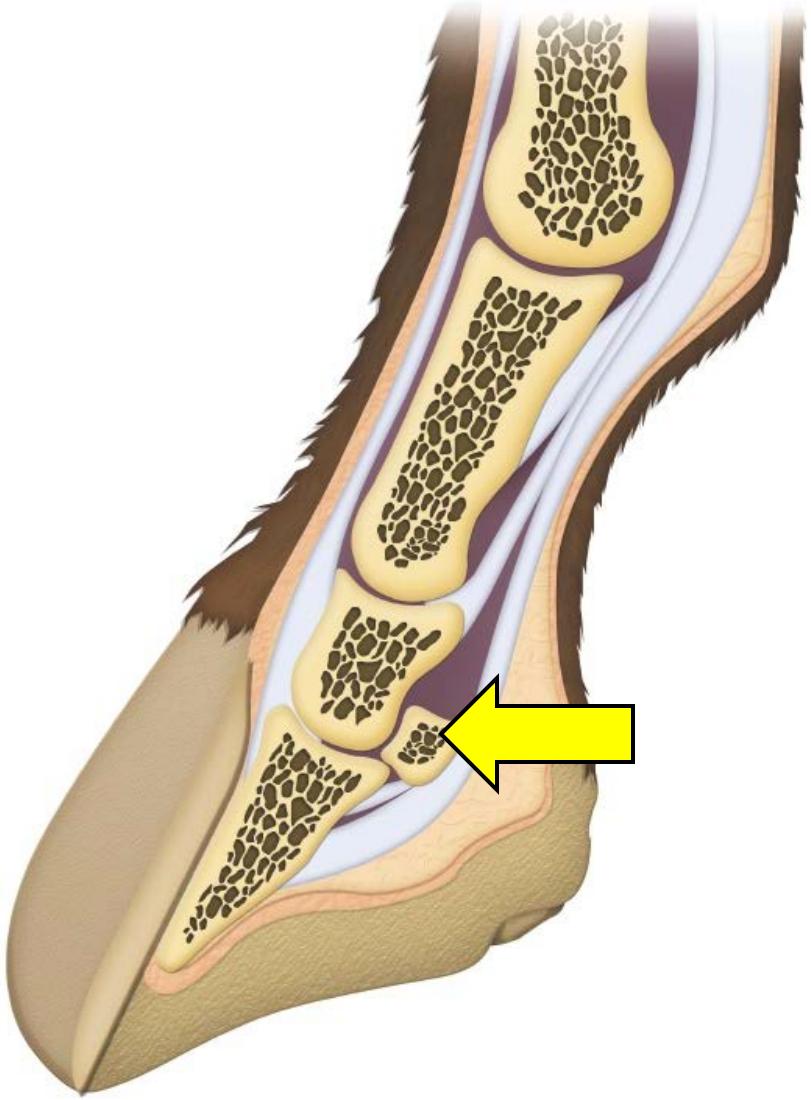

Photo courtesy of How It Works

47. Name the country of origin of this breed known for its jumping ability.

A. Scotland
B. England
C. Ireland
D. Africa

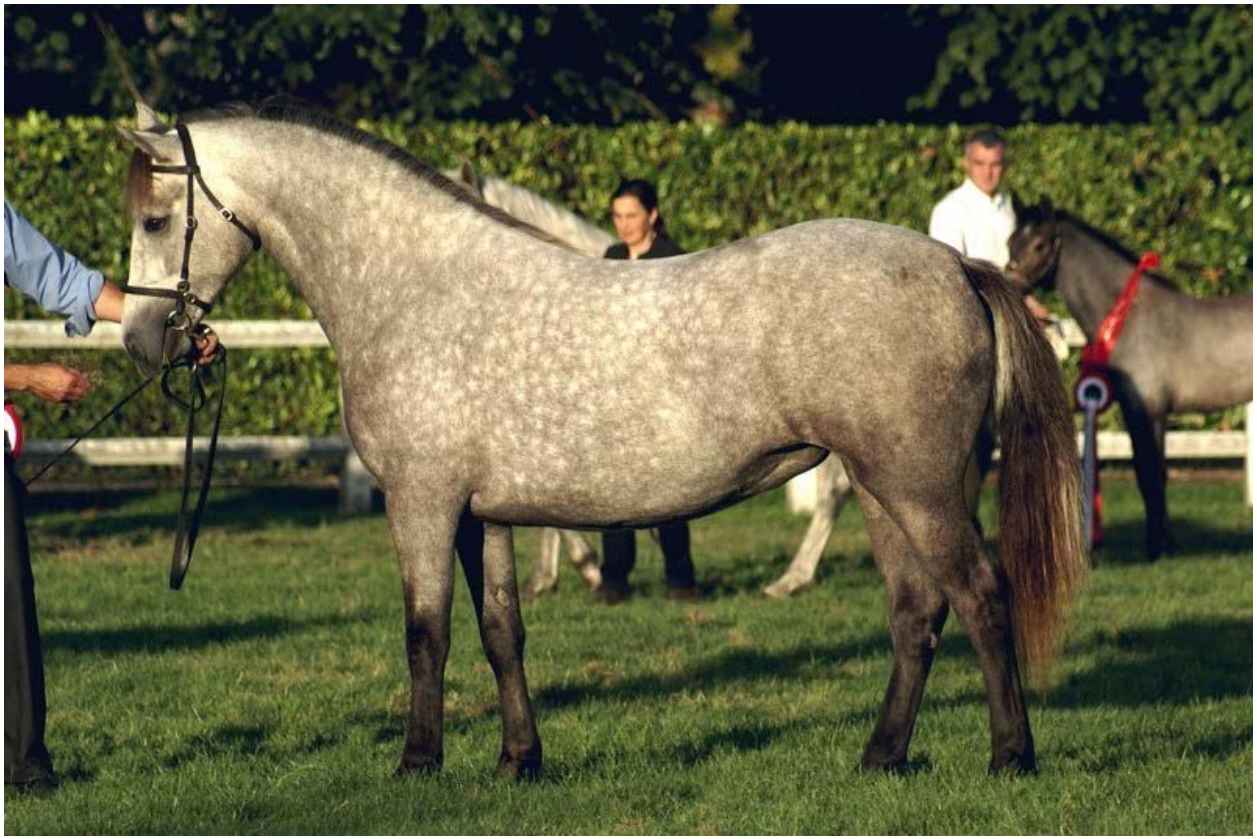

Photo courtesy of ICCPS

48. Name the type of girth pictured.

A. Balding
B. Atherstone
C. Lampwick
D. Straight

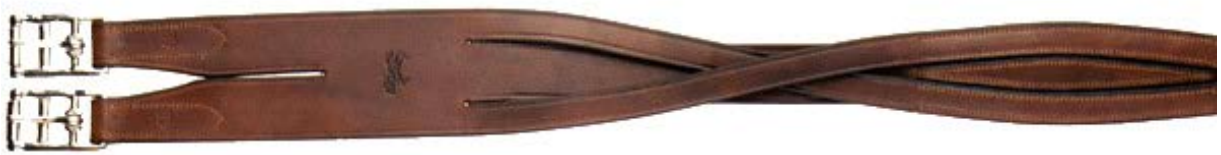

Photo courtesy of Tack Zone

49.

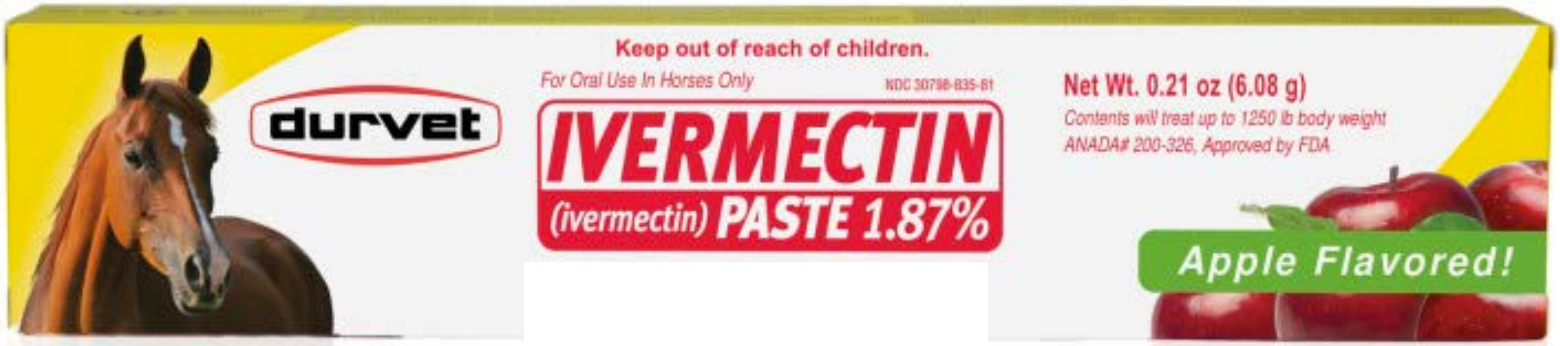

What is this product used for?

A. A supplement
B. A treat
C. A calming substance
D. A de-wormer

Photo courtesy of Animart

50.

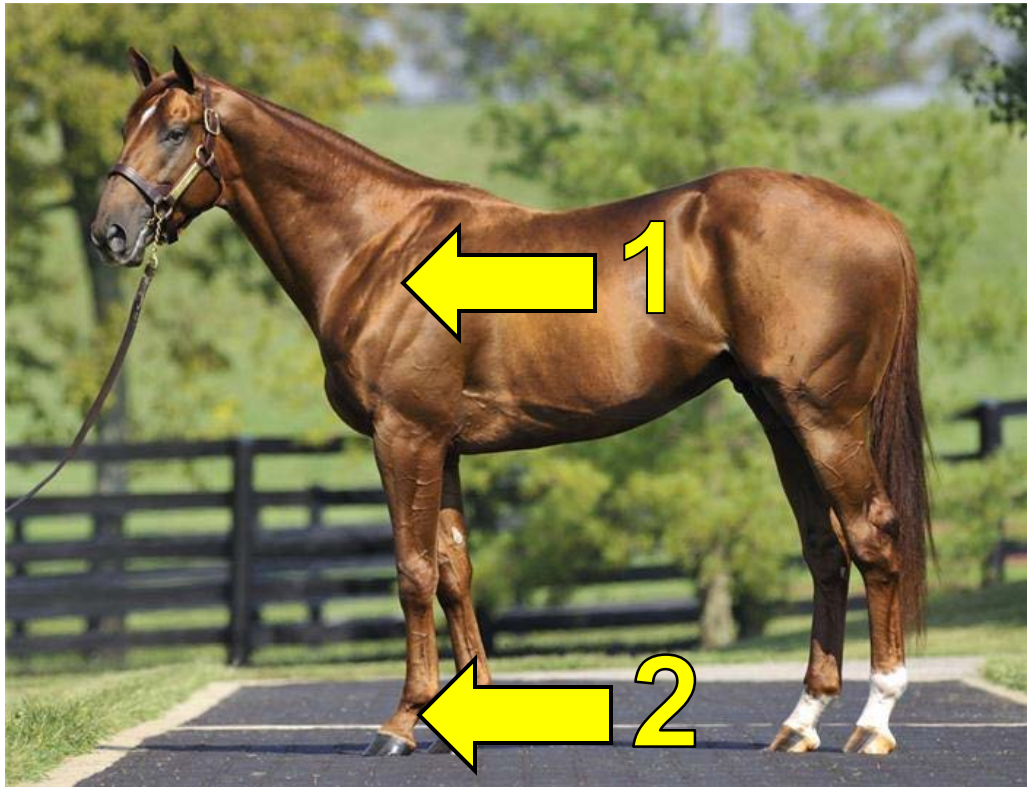

The two body parts marked “1” and “2” should have what slope?

A. Both should be 45°
B. 1 should be 45°
   2 should be 60°
C. 1 should be 60°
   2 should be 45°
D. Both should be 60°

Photo courtesy of Taylor Made Stallions